Add and Subtract

Trace on the correct dotted line to complete each equation with the missing sign + or -.

17 ? 3 = 20

14 ? 6 = 8

9 ? 7 = 16

11 ? 4 = 7

16 ? 7 = 9

Copyright © 2017 Kids Academy Company. All rights reserved

Get more worksheets at www.kidsacademy.mobi