Skip Counting by 5s

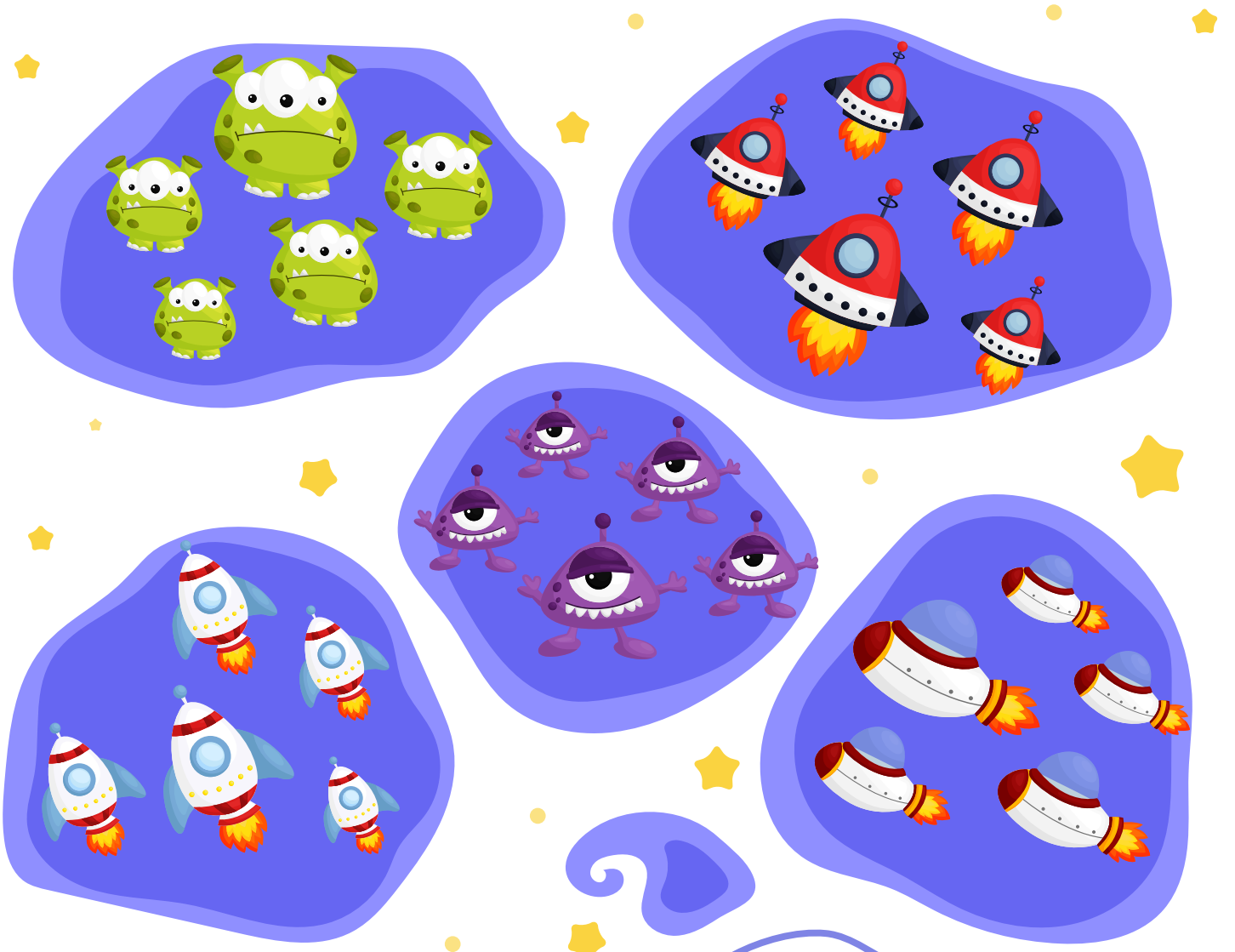

Count by fives and circle the correct number.

How many **aliens** can you see?

5 20 10

How many **spaceships** can you see?

15 10 30

Copyright © 2017 Kids Academy Company. All rights reserved

Get more worksheets at www.kidsacademy.mobi