Addition Quest

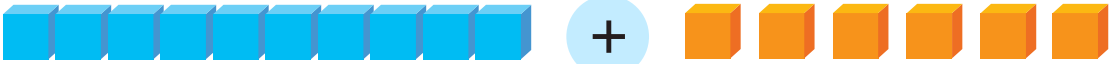

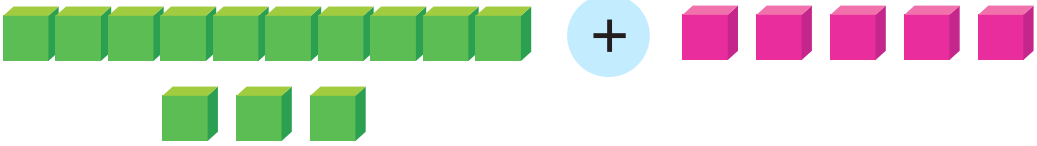

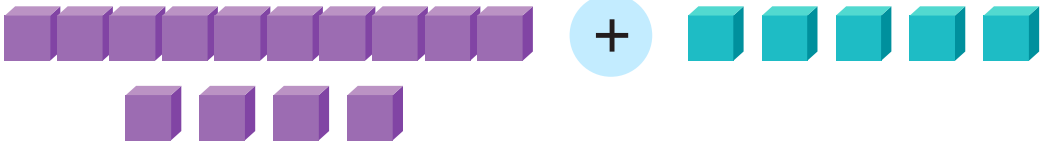

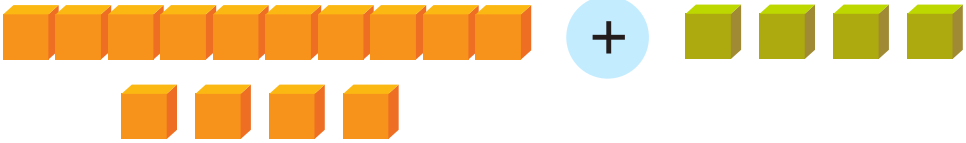

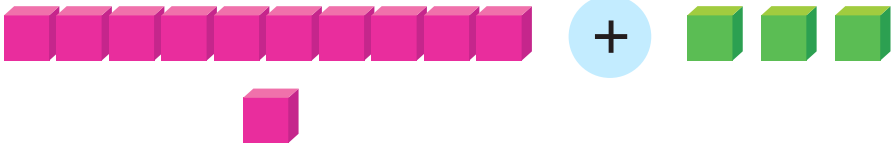

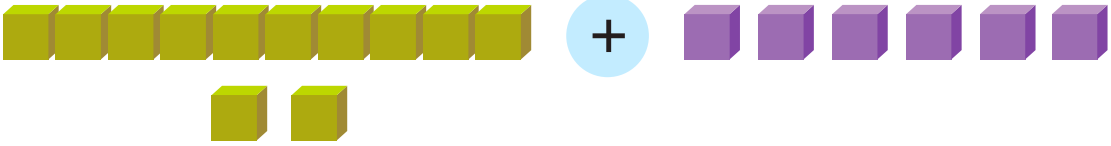

Count the blocks.
Check all the equations that have **18** in total.

Copyright © 2017 Kids Academy Company. All rights reserved

Get more worksheets at www.kidsacademy.mobi