Missing Numbers

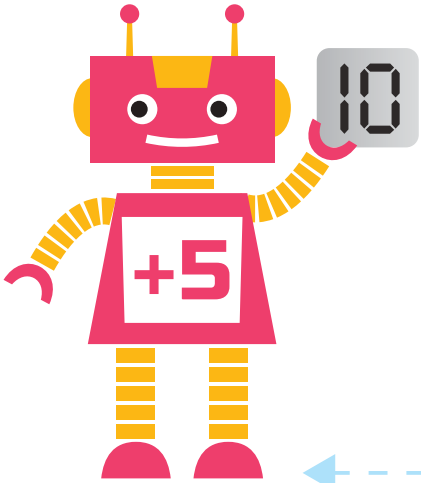

Figure out the rule in each function machine and use it to find the missing number. Trace the dotted line to the robot with the correct rule and number.

10

Input	Output
8	5
17	
12	9

Input	Output
4	9
11	16
	15

14

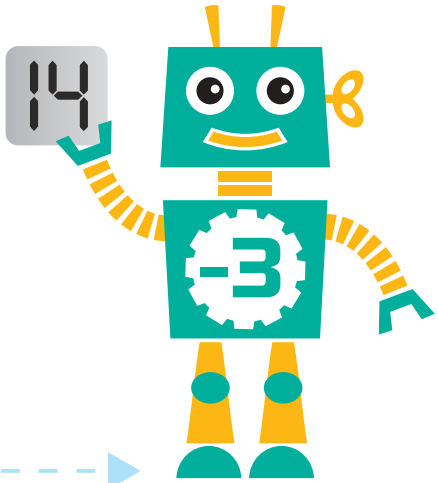

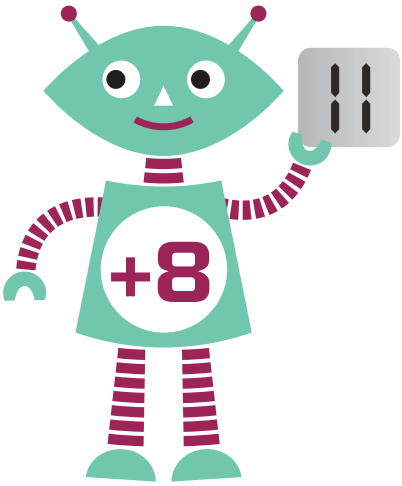

11

Input	Output
9	17
10	18
3	

Input	Output
18	6
13	
19	7

1

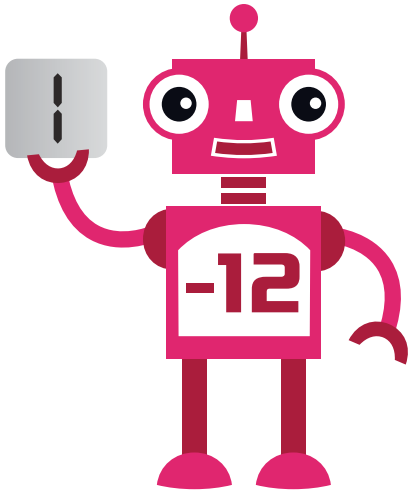

Copyright © 2018 Kids Academy Company. All rights reserved

Get more worksheets at www.kidsacademy.mobi