Ordering Flowers

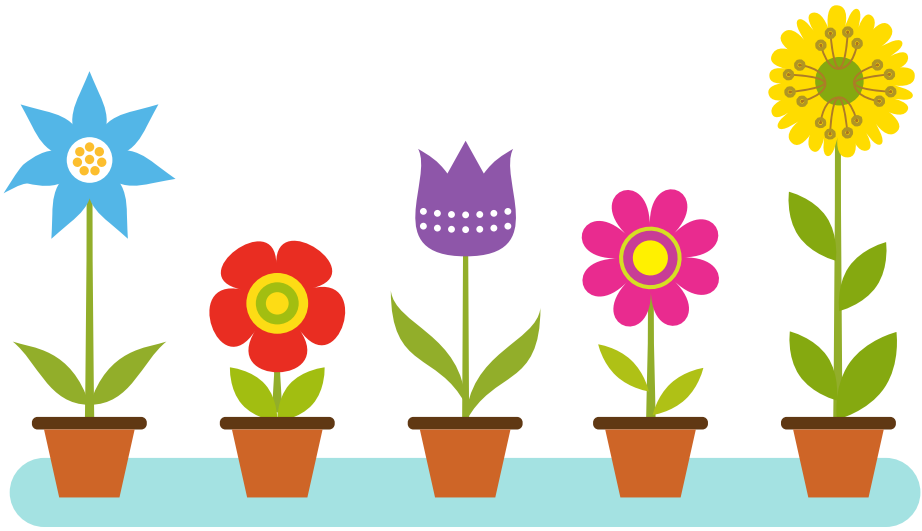

Look at the picture of the flowers. Then answer the questions. Circle the right answers.

1.

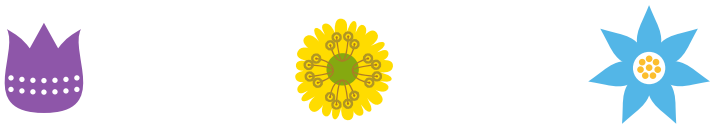

Which flower is the tallest?

2.

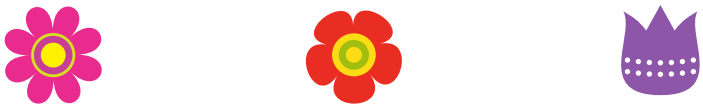

Which is the second shortest flower?

3.

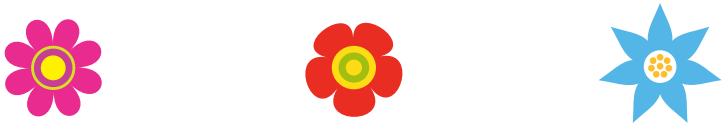

Which flower is shorter than , but taller than ?

4.

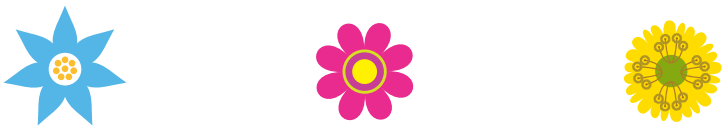

Which flowers are taller than ?

5.

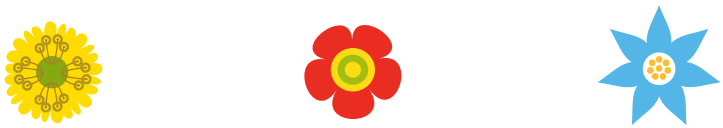

Which flower is shorter than ?

Copyright © 2018 Kids Academy Company. All rights reserved

Get more worksheets at www.kidsacademy.mobi