Tens and Ones

What numbers are shown below? Count the blocks and check the correct answers.

Tens	Ones
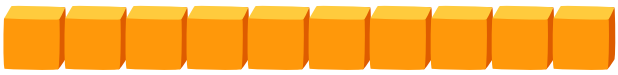	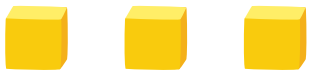

10 ☐ 13 ☐ 17 ☐

Tens	Ones
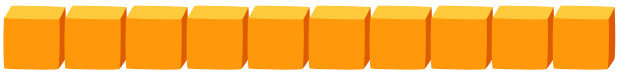	

15 ☐ 19 ☐ 10 ☐

Tens	Ones
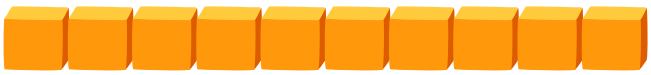	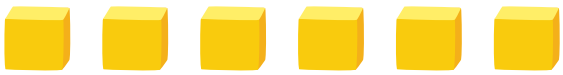

8 ☐ 12 ☐ 16 ☐

Tens	Ones
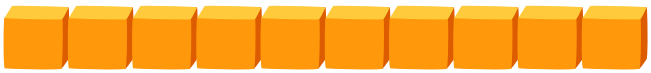	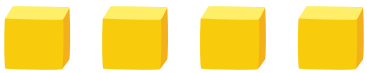

14 ☐ 11 ☐ 4 ☐

Copyright © 2017 Kids Academy Company. All rights reserved

Get more worksheets at www.kidsacademy.mobi