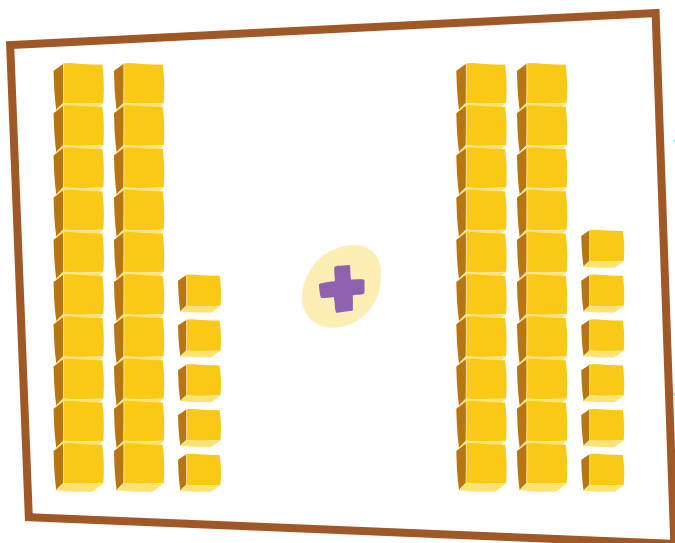


# WHAT EQUATION IS THAT?!

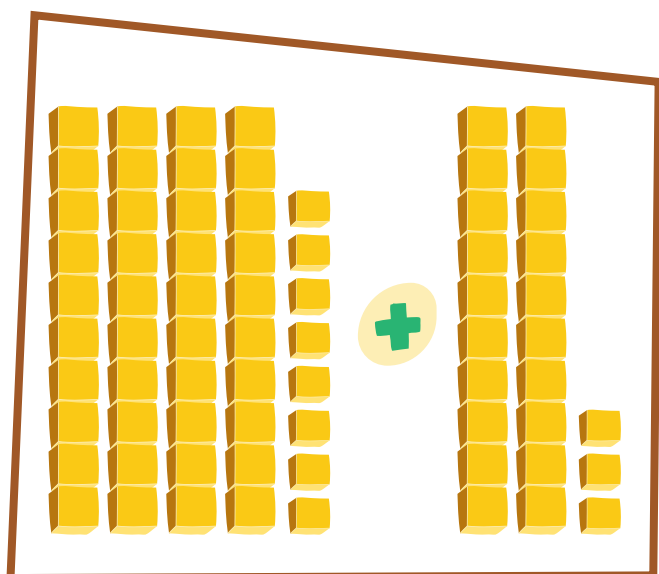
Trace a line to the correct equation illustrated by each group of base ten blocks.



$$25 + 26 = 51$$




$$20 + 26 = 46$$



$$44 + 23 = 67$$



$$48 + 23 = 71$$



$$36 + 34 = 70$$



$$36 + 39 = 75$$