Drawing to Help us Subtract

Let's subtract **Arctic animals**. Read the word problem and check the drawing that matches. Then, circle the answer to the problem.

1.

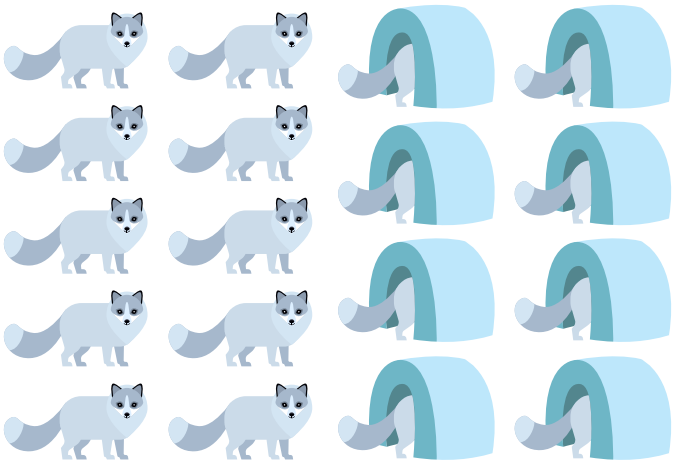

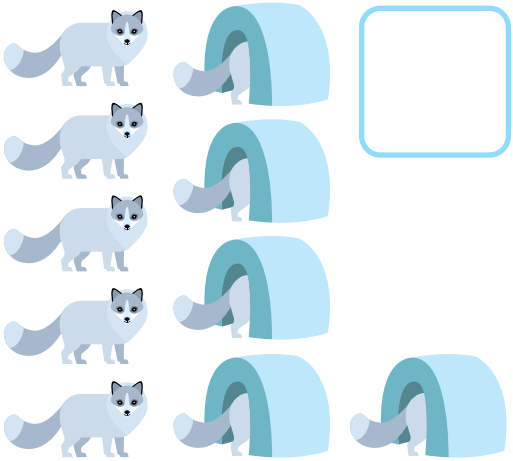

There were **18** foxes and **8** hid in a cave. How many arctic foxes are left?

8 10 5

2.

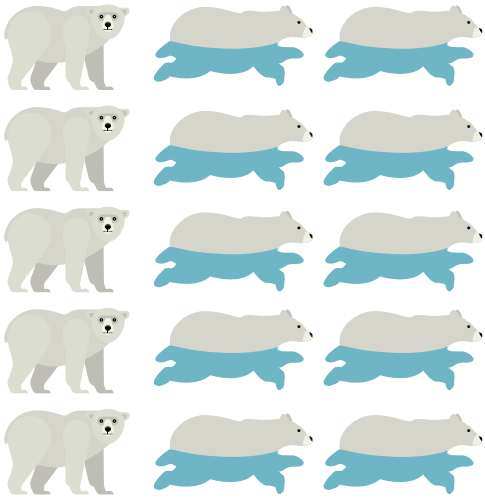

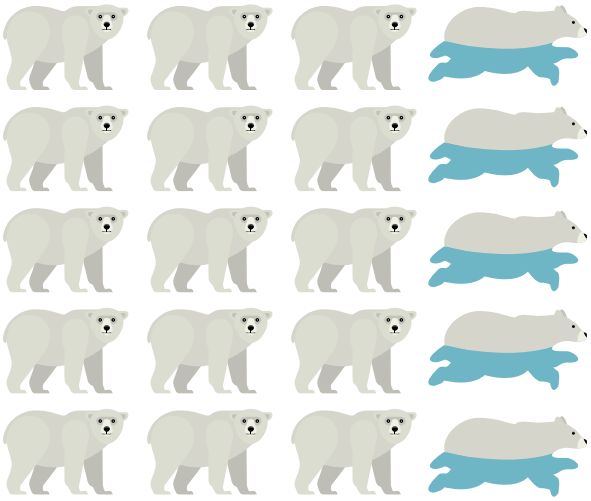

There were **20** polar bears and **5** dove into the water. How many polar bears are left?

15 10 5

Copyright © 2019 Kids Academy Company. All rights reserved

Get more worksheets at www.kidsacademy.mobi