Number Bonds in an Ecosystem

Look at each number bond. Use subtraction to find the missing number. Check the correct equation.

6 2 ?	6 - 2 = 4	6 - 2 = 6	6 - 2 = 3
16 ? 4	16 - 4 = 14	16 - 4 = 10	16 - 4 = 12
9 ? 6	9 - 6 = 4	9 - 6 = 3	9 - 6 = 2
17 2 ?	17 - 2 = 14	17 - 2 = 12	17 - 2 = 15

Copyright © 2019 Kids Academy Company. All rights reserved

Get more worksheets at www.kidsacademy.mobi