Base 10 Blocks: Part 1

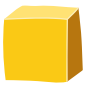

Circle the number that is shown by base-10 blocks. Then, check the box with the number correctly shown in expanded form.

= 1

1 cube

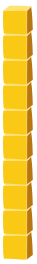

= 10

1 long

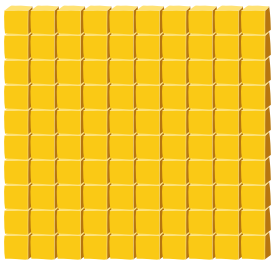

= 100

1 flat

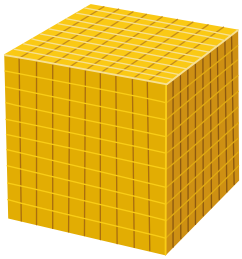

= 1000

1000 cubes

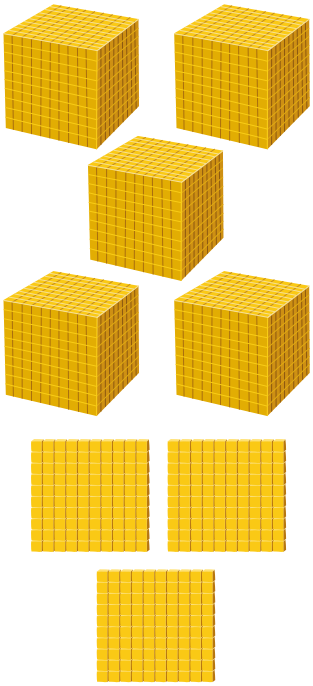

530 5500 5300

8000

☐ 5000+300

☐ 500+3000

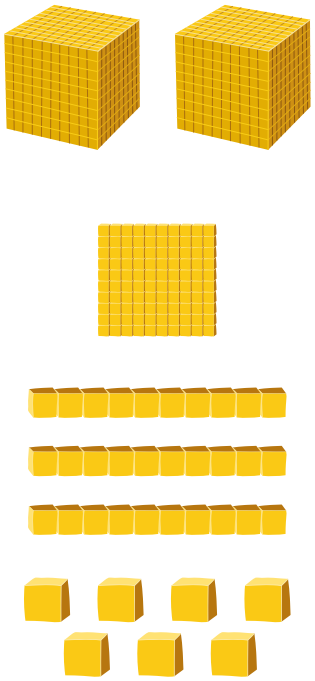

3307 2037 2328

2137

☐ 200+100+30+7

☐ 2000+100+30+7

Copyright © 2018 Kids Academy Company. All rights reserved

Get more worksheets at www.kidsacademy.mobi