Regrouping with Base 10 Blocks

Use the base 10 blocks to help you add the two numbers then circle the correct sum. Remember that once you get 10 or more ones, you have to regroup and move that group of 10 from the ones column to the tens column.

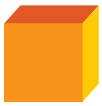

1 cube = **1**

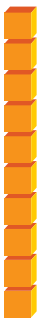

1 long = **10**

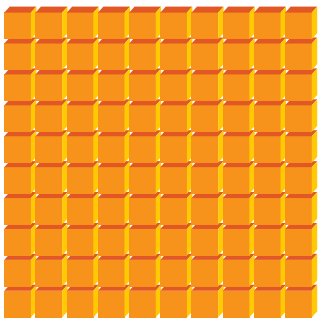

1 flat = **100**

427

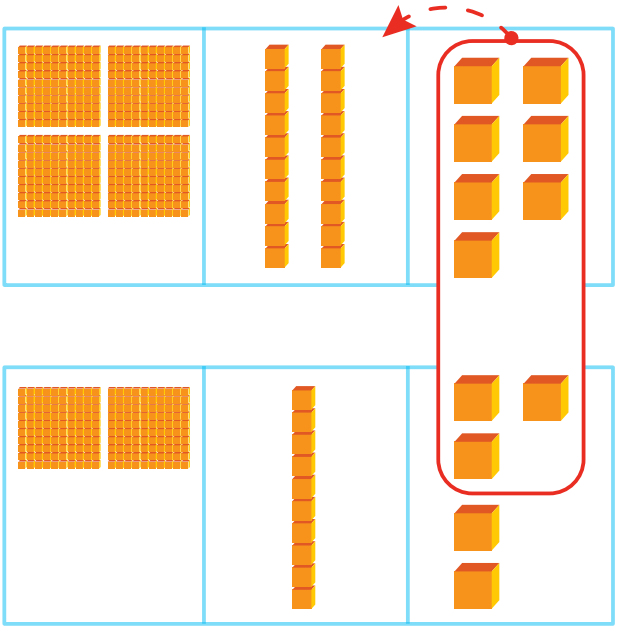

+

215

=

642 632

637 732

354

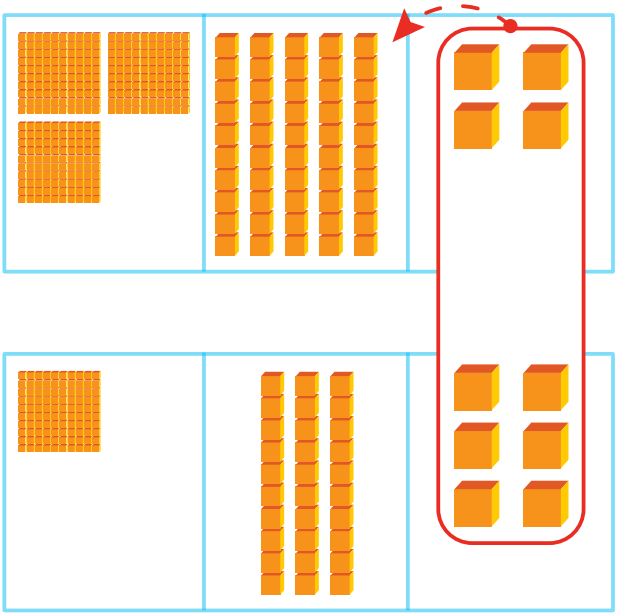

+

136

=

4810 490

580 489

Copyright © 2018 Kids Academy Company. All rights reserved

Get more worksheets at www.kidsacademy.mobi