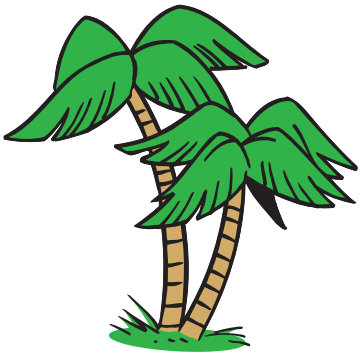

Jungle Math: Length

Look at the pictures. Check the correct answer.

Check the monkey that has the shorter tail.

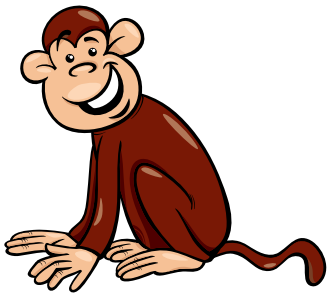

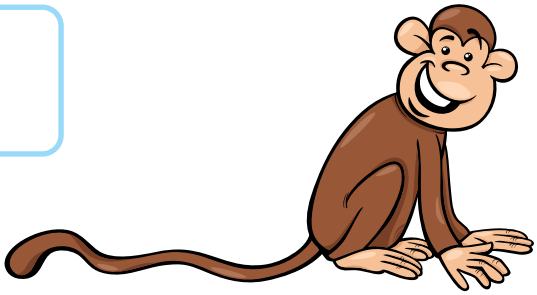

Check the one which is longer.

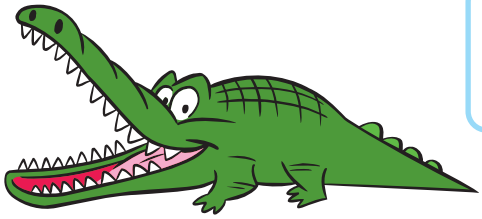

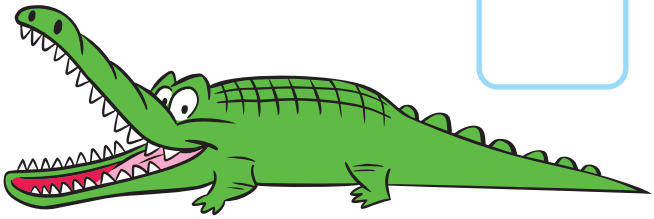

Are these snakes equally long?

YES

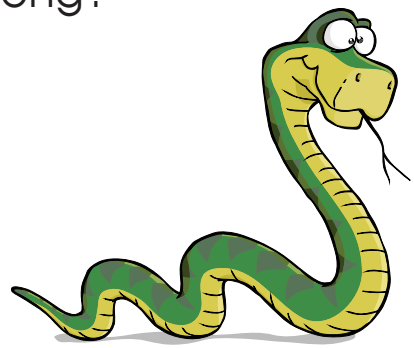

NO

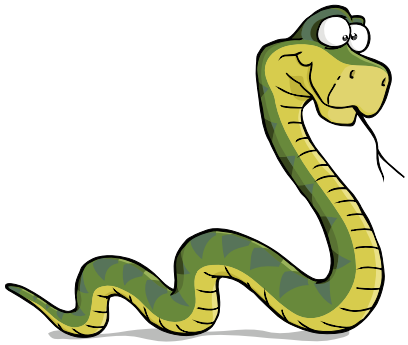

Do these lions have equally long tails?

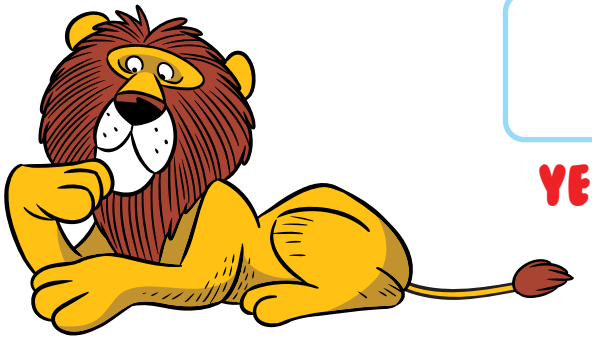

YES

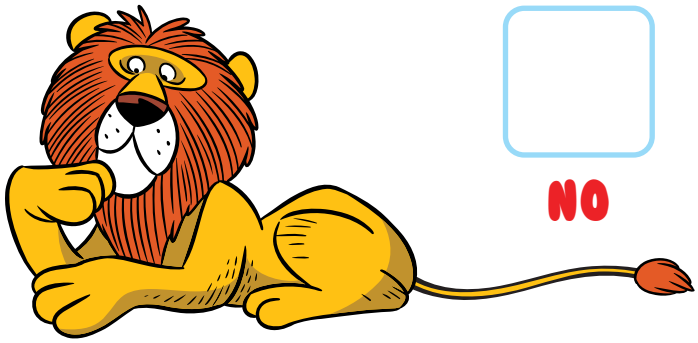

NO

Copyright © 2017 Kids Academy Company. All rights reserved

Get more worksheets at www.kidsacademy.mobi