Farmer's Market Math

Look at the pictures. Circle the correct answer.

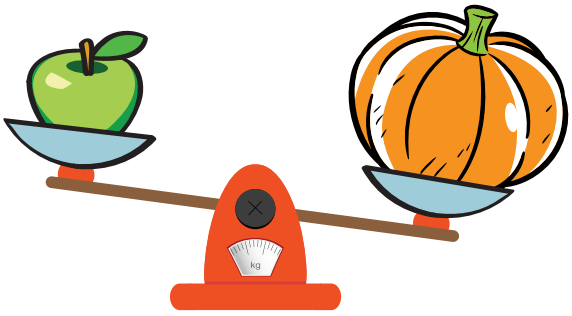

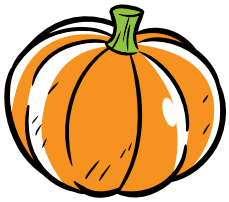

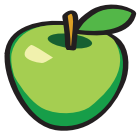

Which one is heavier?

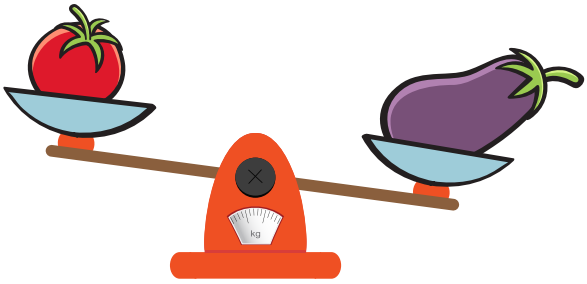

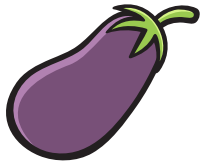

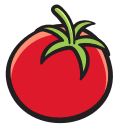

Which one is heavier?

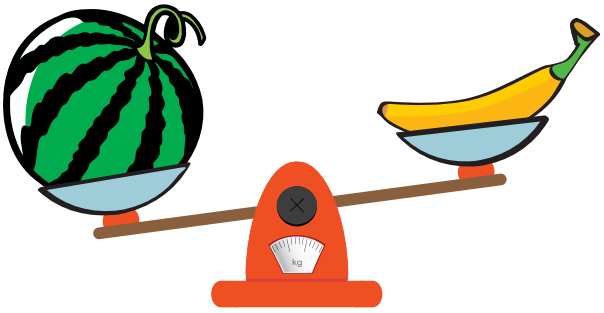

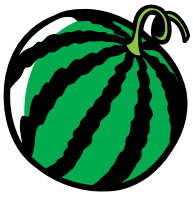

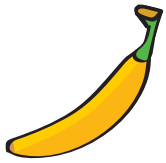

Which one is lighter?

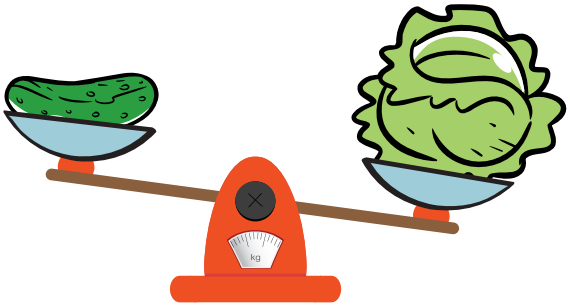

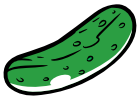

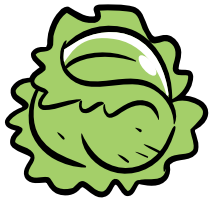

Which one is lighter?

Copyright © 2017 Kids Academy Company. All rights reserved

Get more worksheets at www.kidsacademy.mobi