Flower Math: Measuring Length

Find the length of these flowers by comparing them to the number of red beads. Circle the correct number.

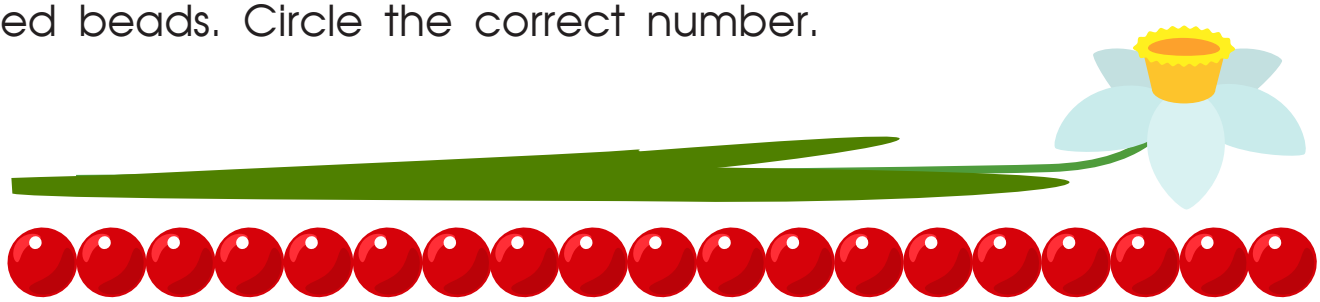

9 19 15

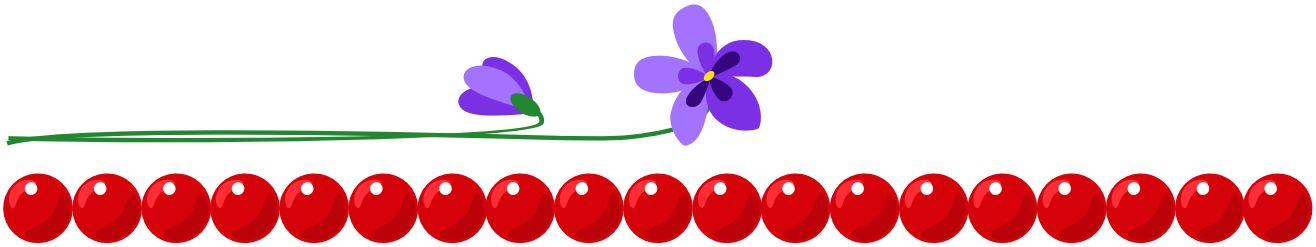

9 11 15

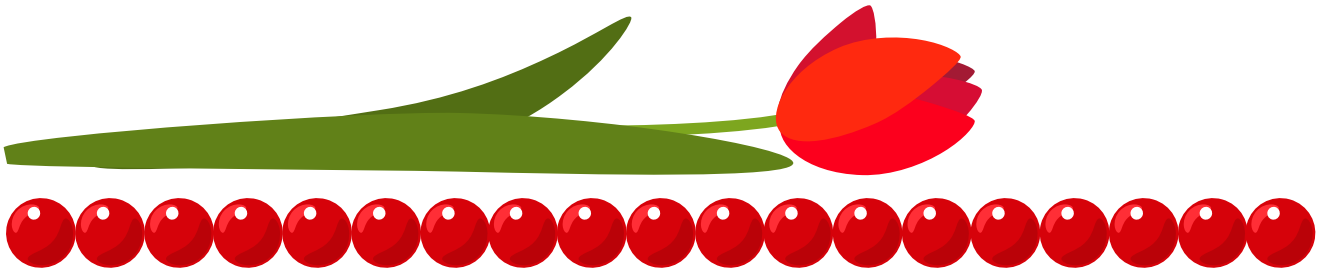

14 7 11

Copyright © 2017 Kids Academy Company. All rights reserved

Get more worksheets at www.kidsacademy.mobi