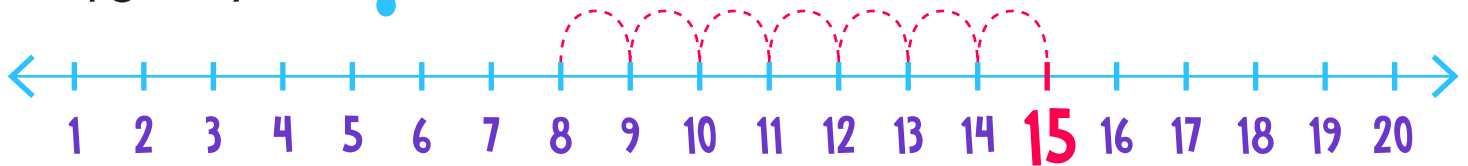


Count back to subtract using the number line.
Circle the correct total.

$$15 - 7 = ?$$




8

7

5

6

$$20 - 8 = ?$$



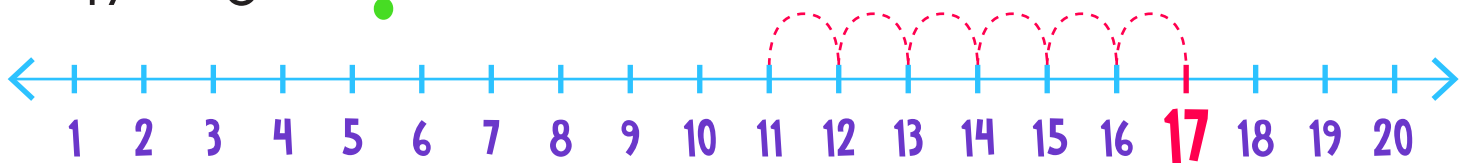
9

11

12

10

$$17 - 6 = ?$$



9

8

11

15