Sweet Fractions

Compare the fraction of cake slices left over.
Circle the correct comparison symbol.

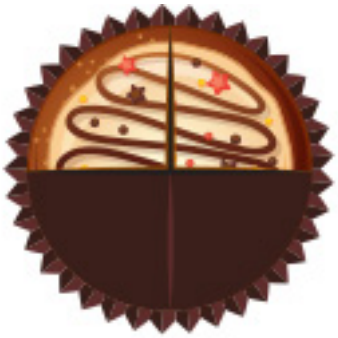

2/4 < = > 3/4

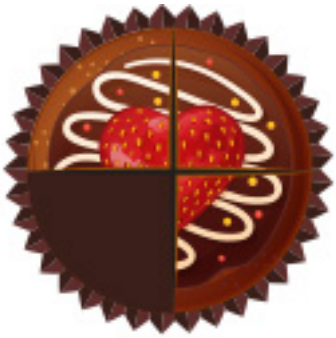

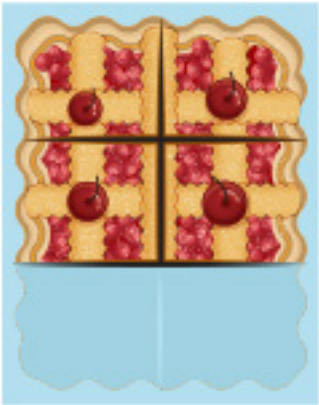

4/6 < = > 3/6

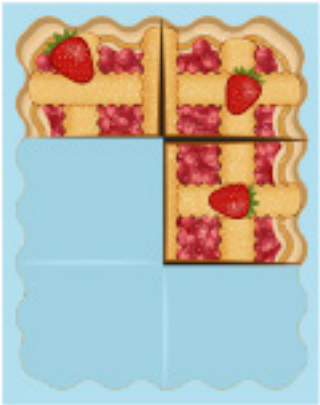

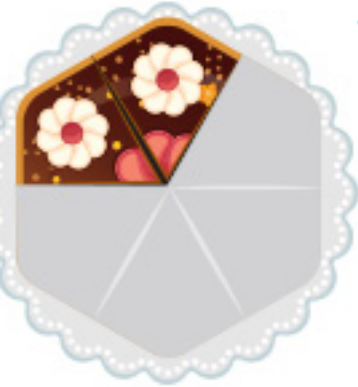

2/6 < = > 2/6

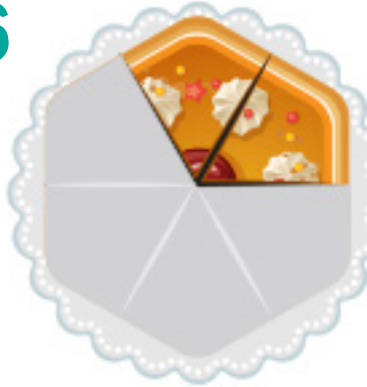

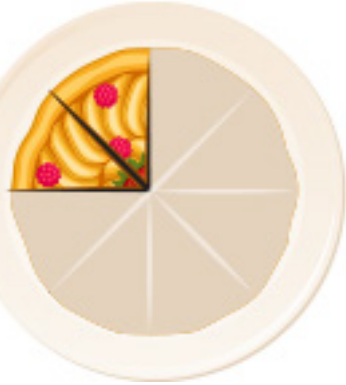

2/8 < = > 5/8

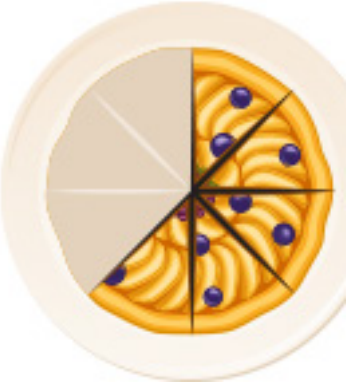

Copyright © 2017 Kids Academy Company. All rights reserved

Get more worksheets at www.kidsacademy.mobi