Addition and Subtraction Within 100: Assessment 1

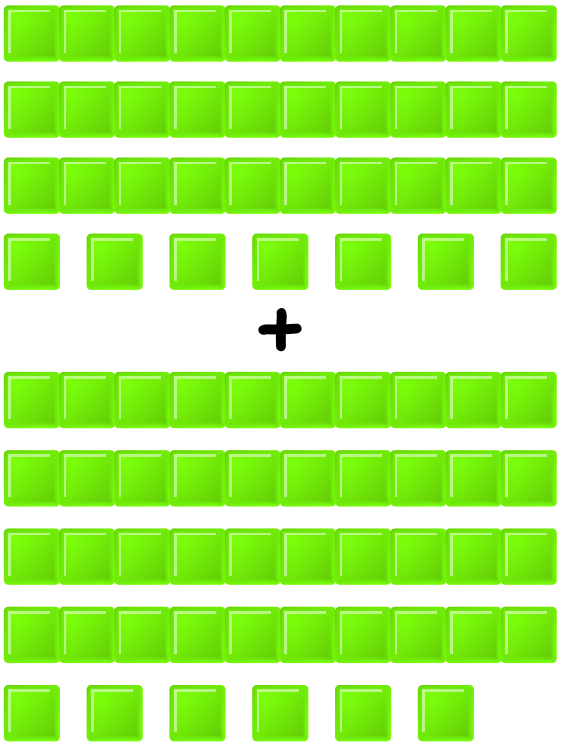

Check the correct sum to solve the addition problems.

37 + 46 = ?

81 83 84

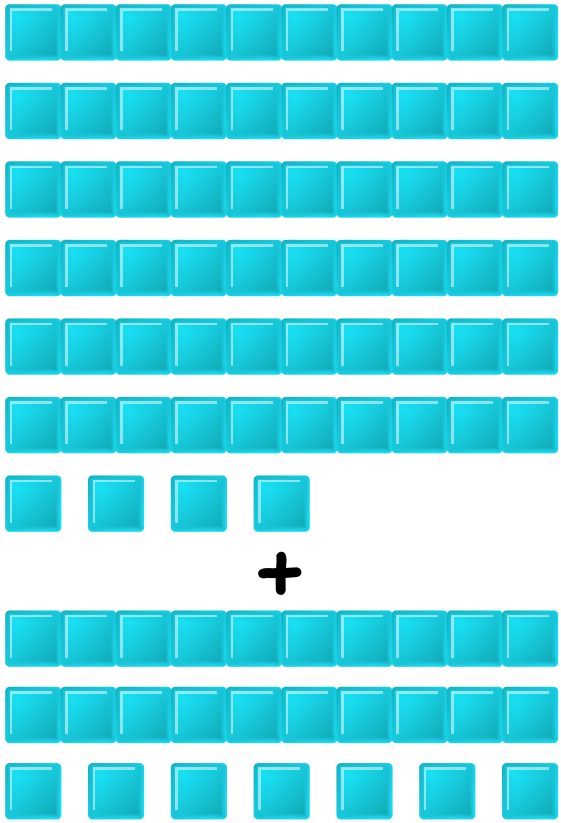

64 + 27 = ?

89 90 91

47 + 10 = ?

56 57

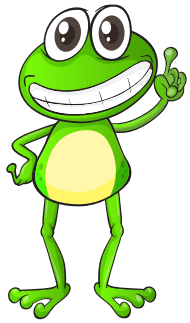

10 + 83 = ?

93 95

Copyright © 2018 Kids Academy Company. All rights reserved

Get more worksheets at www.kidsacademy.mobi