Find the Missing Number

Find the missing number. Check the correct box.

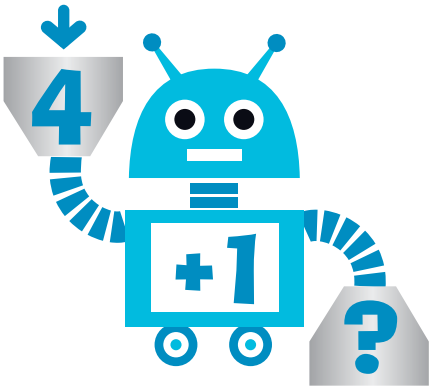

5 ☐ 3 ☐ 6 ☐

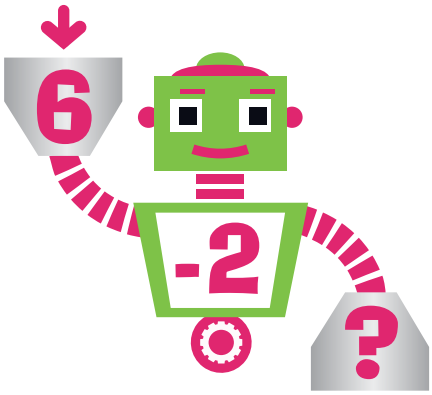

3 ☐ 4 ☐ 8 ☐

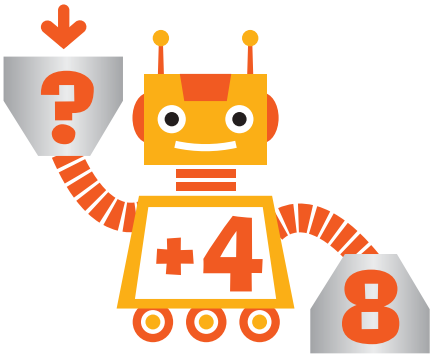

2 ☐ 6 ☐ 4 ☐

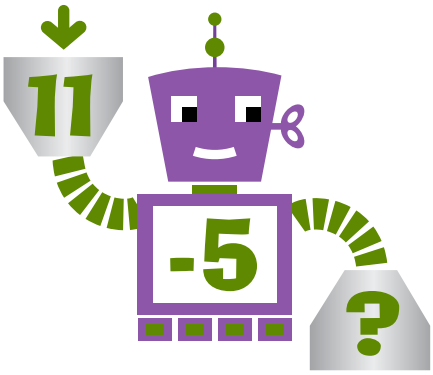

7 ☐ 6 ☐ 5 ☐

Copyright © 2018 Kids Academy Company. All rights reserved

Get more worksheets at www.kidsacademy.mobi