Pizza Fractions

Circle the pizzas that match the fractions.

2/3

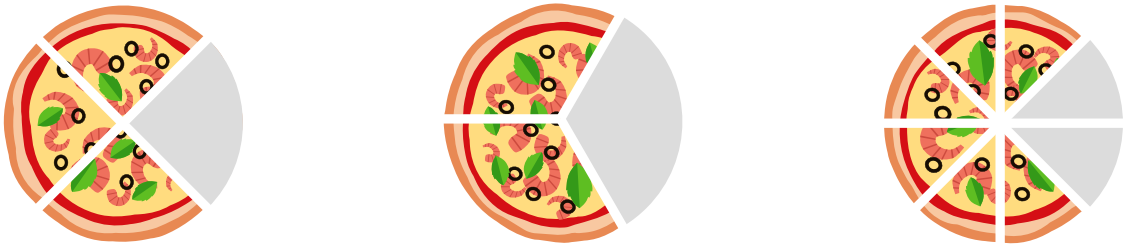

3/4

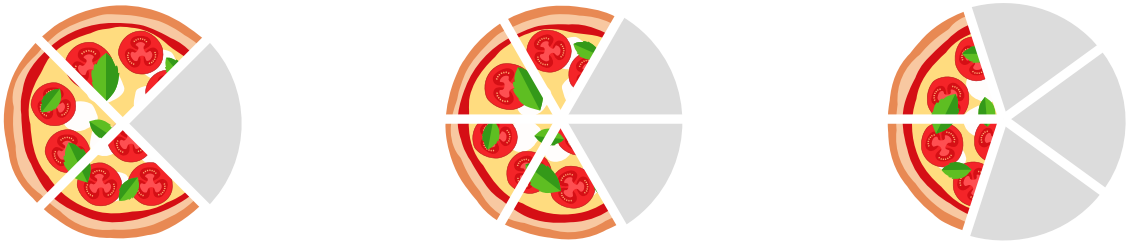

2/5

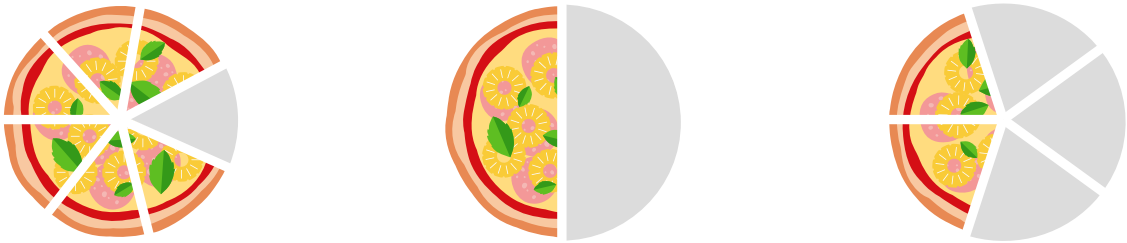

5/6

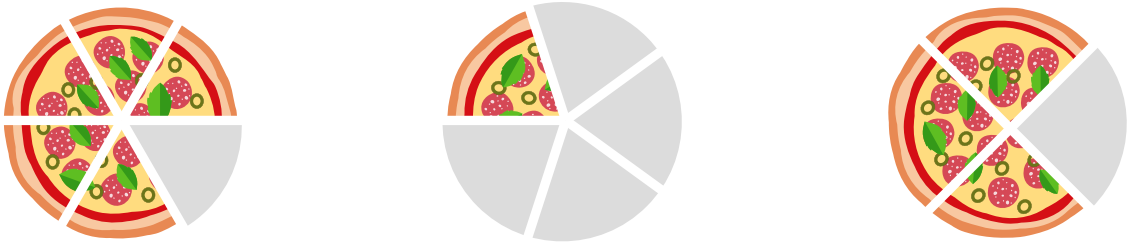

Copyright © 2017 Kids Academy Company. All rights reserved

Get more worksheets at www.kidsacademy.mobi