Regrouping with Base Ten Blocks

Regroup to solve the addition problems.
Check the correct sum.

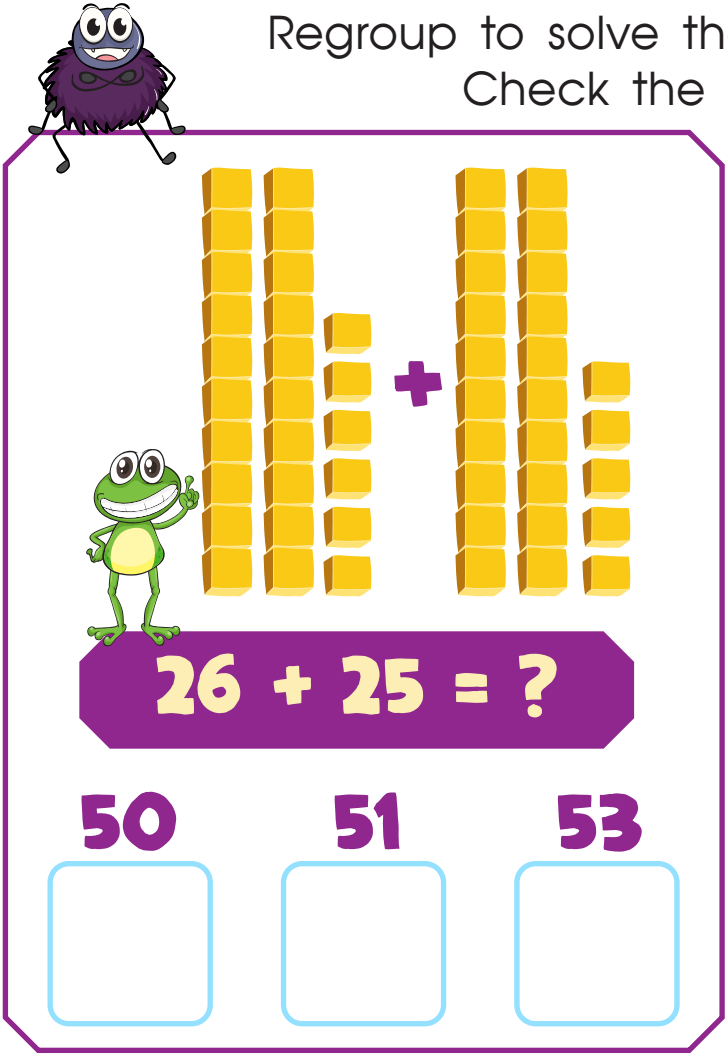

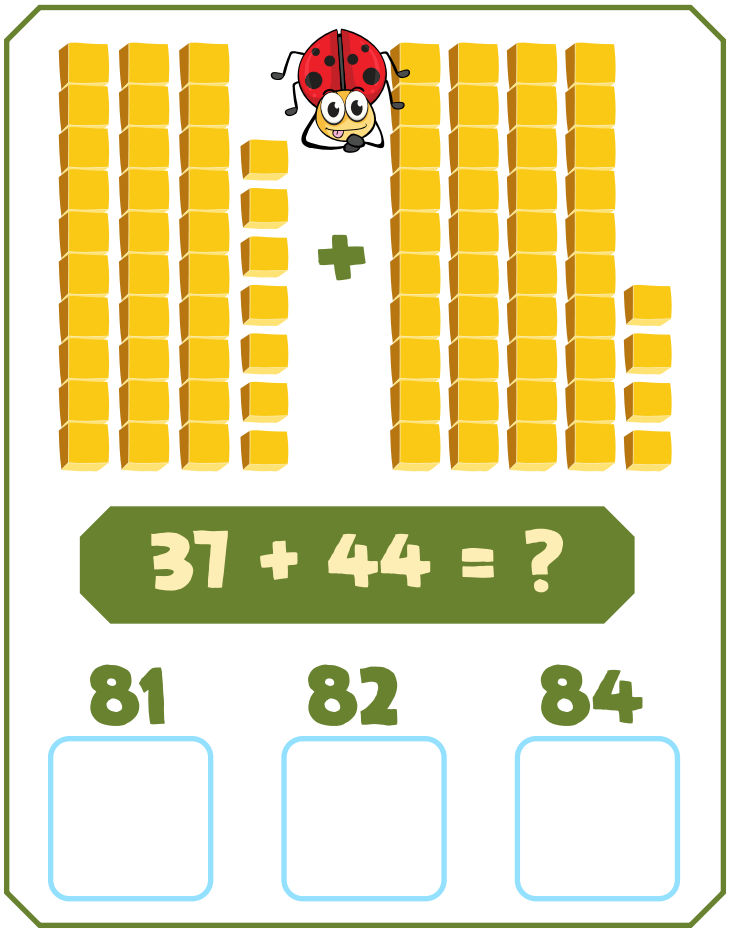

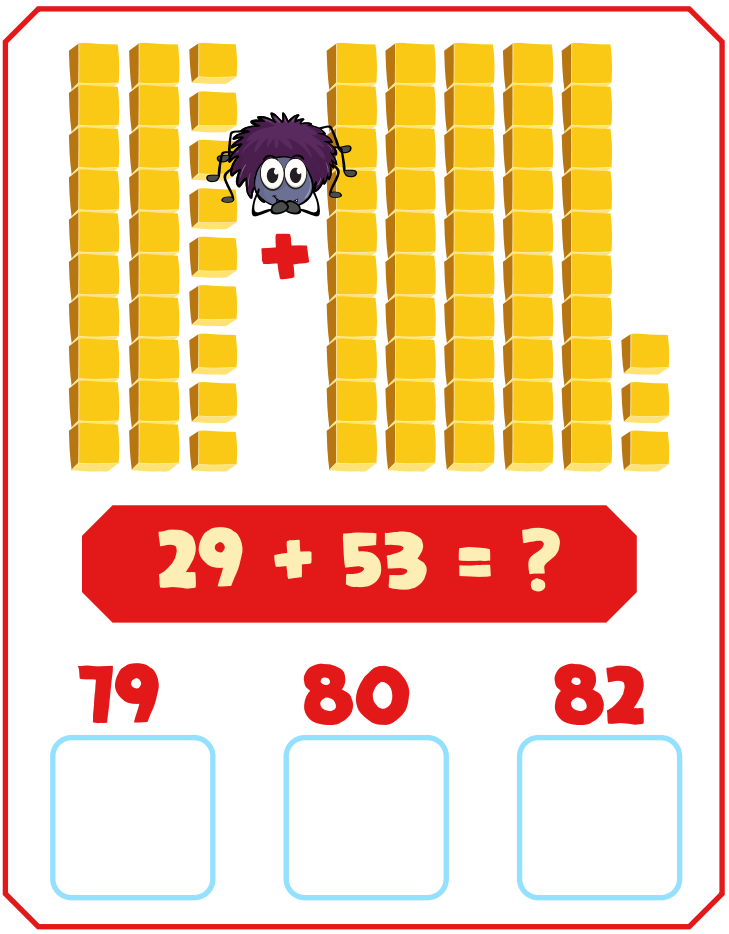

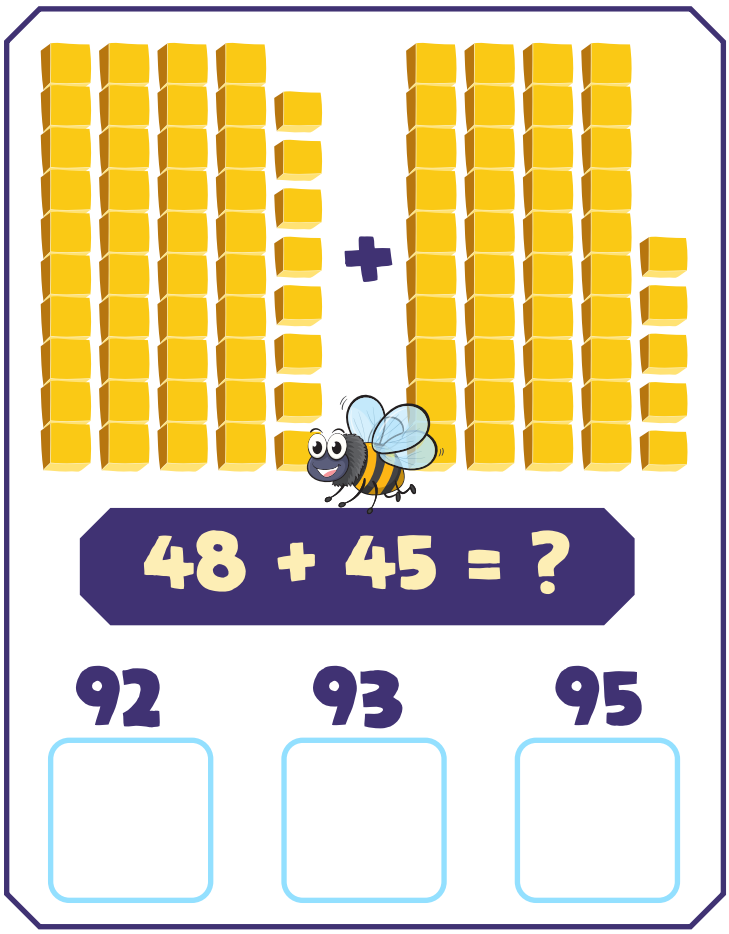

Copyright © 2018 Kids Academy Company. All rights reserved

Get more worksheets at www.kidsacademy.mobi