Subtracting TENS

KIDS ACADEMY

Solve the subtraction problems. Underline the correct answers.

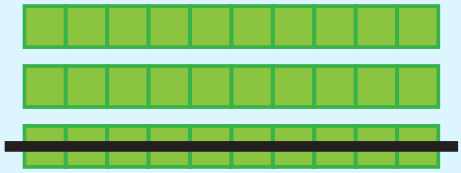

30 − 10 = ?

20

10

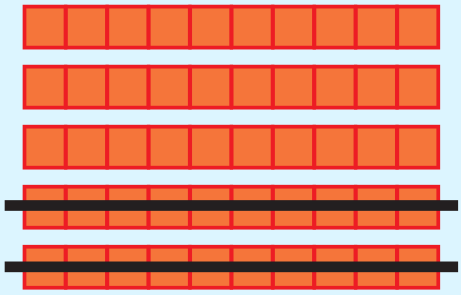

50 − 20 = ?

20

30

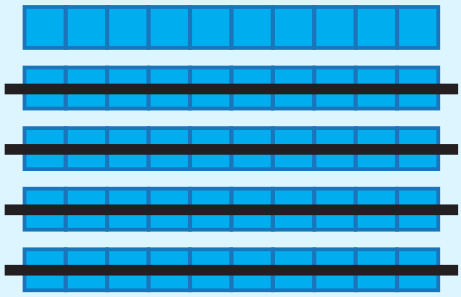

50 − 40 = ?

0

10

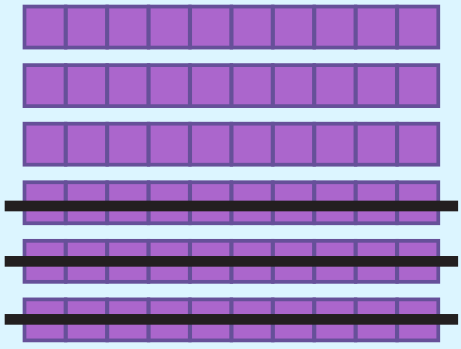

60 − 30 = ?

30

40

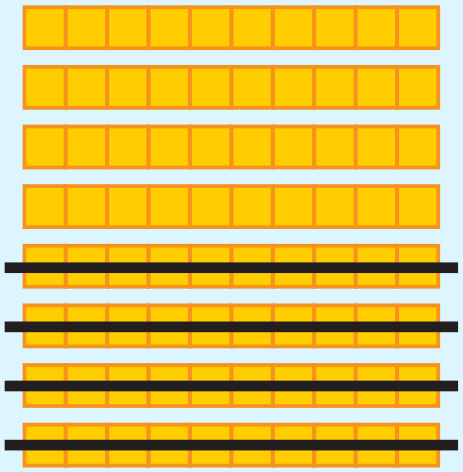

80 − 40 = ?

50

40

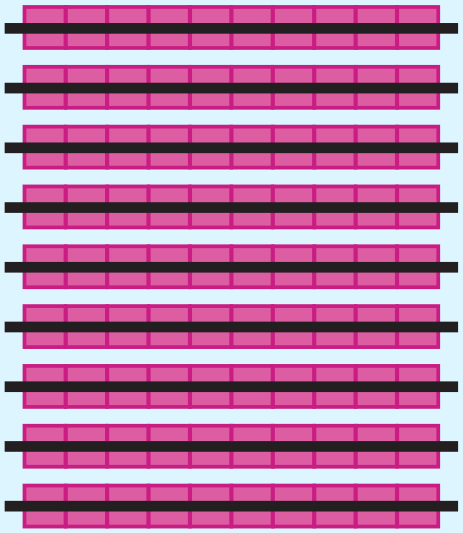

90 − 90 = ?

80

0

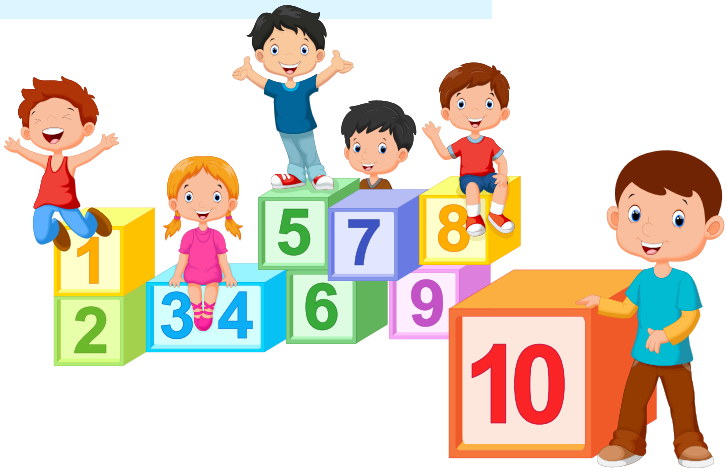

Copyright © 2018 Kids Academy Company. All rights reserved

Get more worksheets at www.kidsacademy.mobi