Subtracting with Base Ten Blocks

Look at the subtraction problems with base ten blocks.
The blocks that are taken away are crossed out.
Count the blocks that aren't crossed out to find the difference.

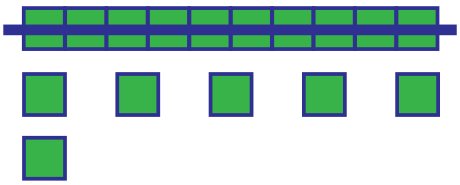	16 -10 ?	6	10	5
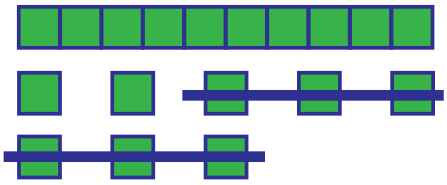	18 - 6 ?	14	12	15
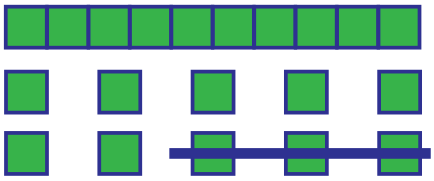	20 - 3 ?	15	17	7
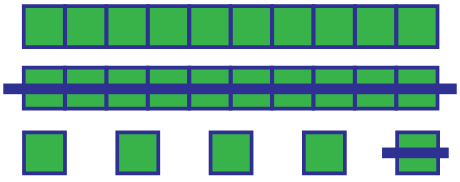	25 - 11 ?	12	13	14

Copyright © 2018 Kids Academy Company. All rights reserved

Get more worksheets at www.kidsacademy.mobi