SHAPE EXPLOSION

Some whole shapes got exploded into equal parts!
Which shape in each pair exploded into smaller shares?
Circle the correct number of shares for that shape.

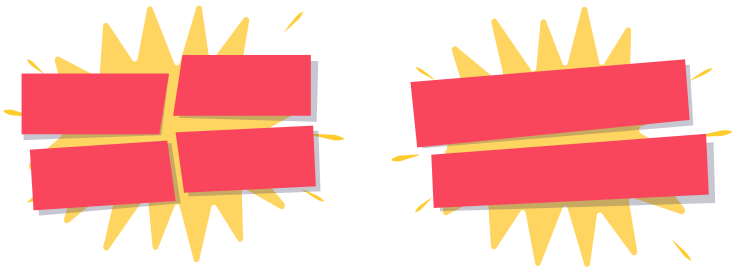

1 2 4

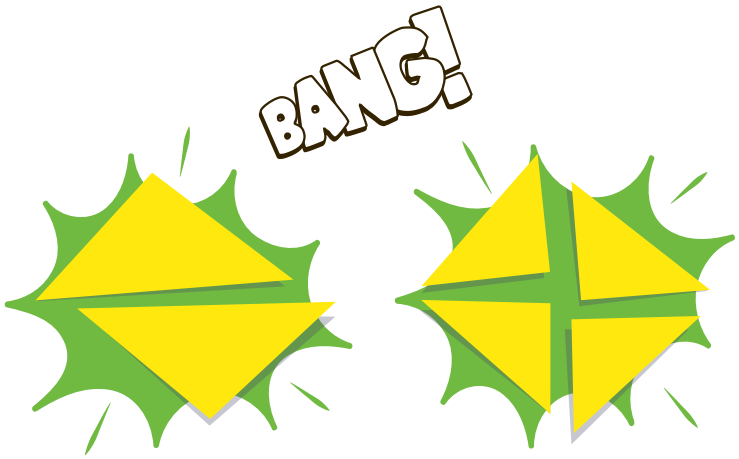

4 5 2

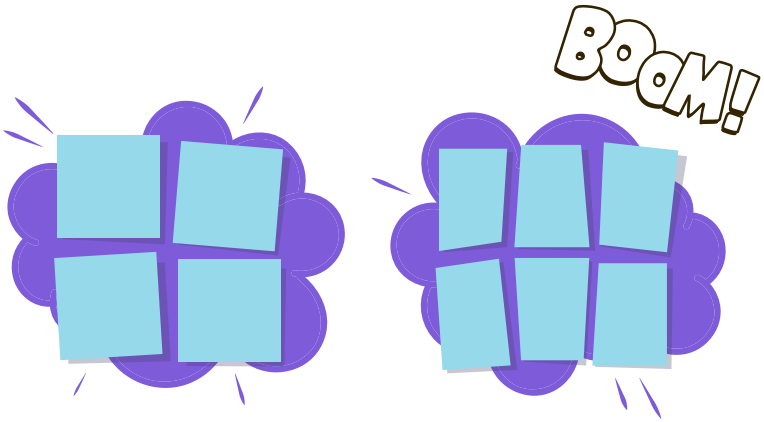

6 4 8

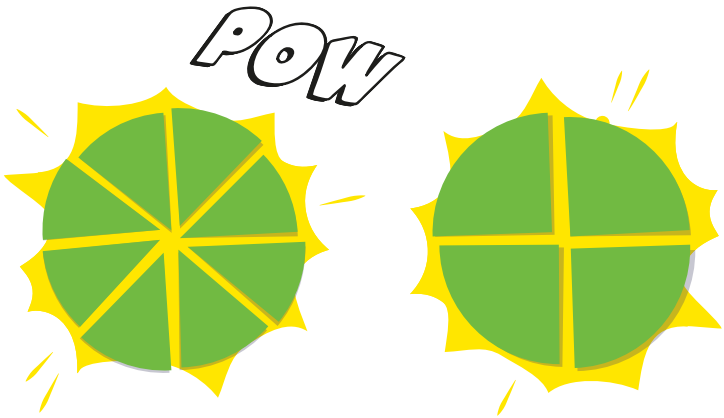

10 4 8

Copyright © 2017 Kids Academy Company. All rights reserved

Get more worksheets at www.kidsacademy.mobi