DOUBLE FACTS: Total Matching. Part I

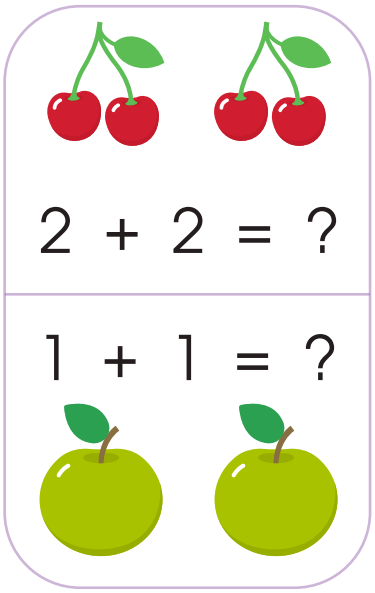

Solve the equations below.
Trace on the dotted line to the correct total.

2

4

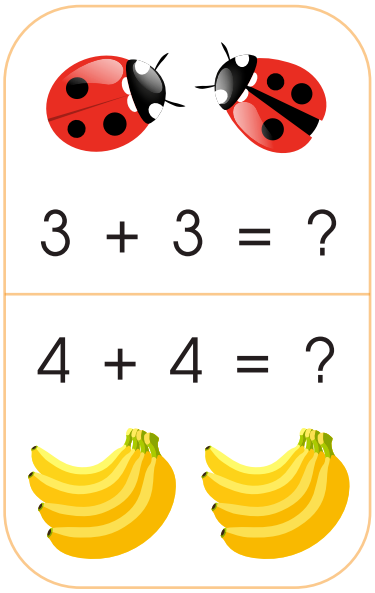

6

8

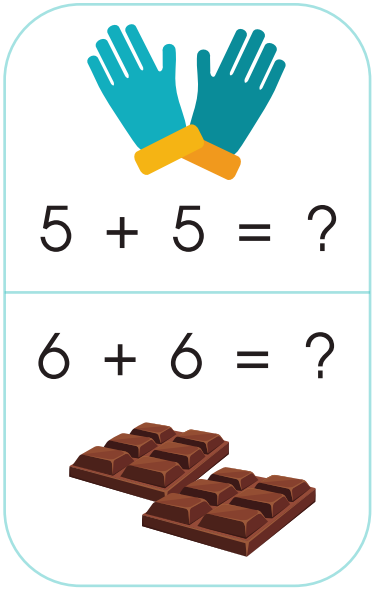

12

10

Copyright © 2017 Kids Academy Company. All rights reserved

Get more worksheets at www.kidsacademy.mobi