Birdy GRAPH MATCHING

Which of the pictures is represented in the graph?
Check the correct answer.

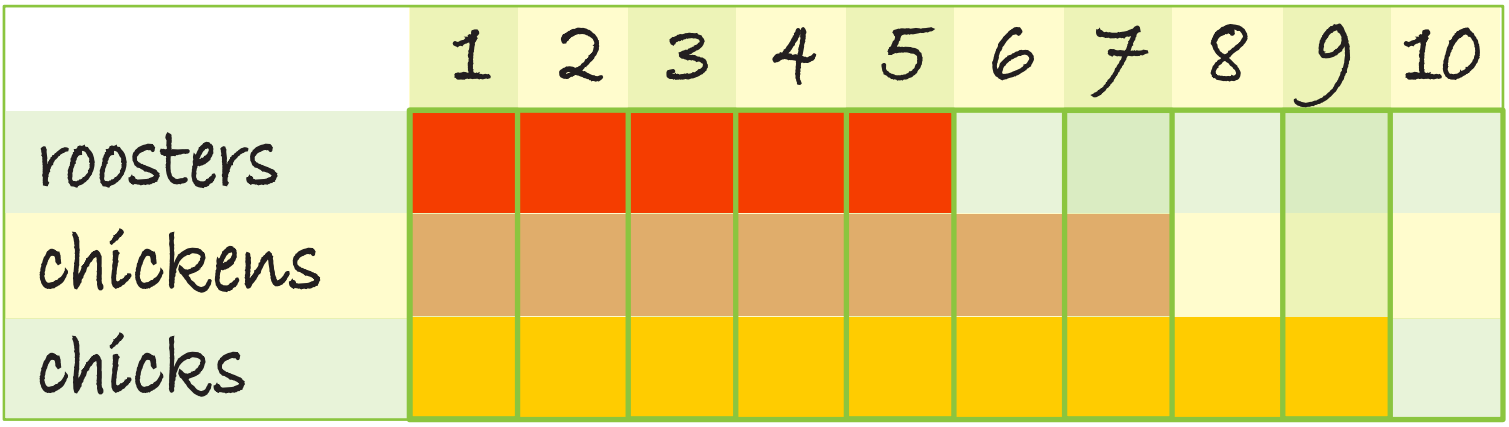

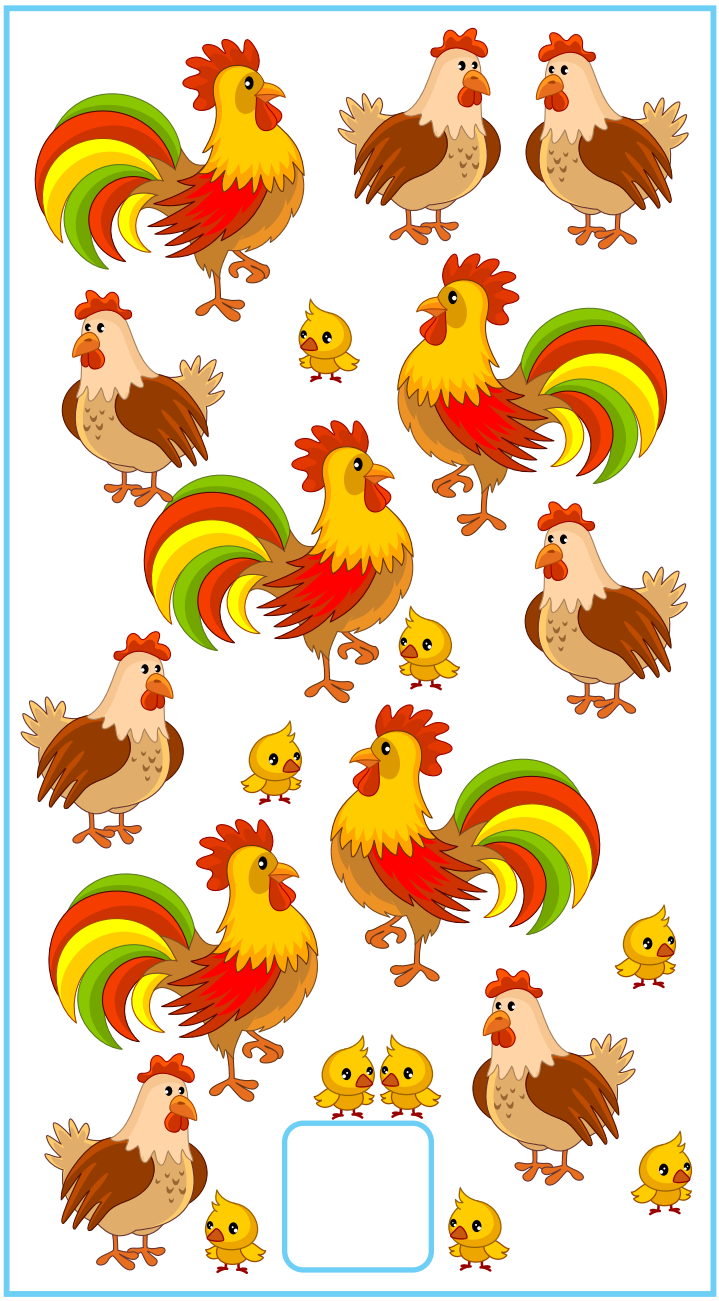

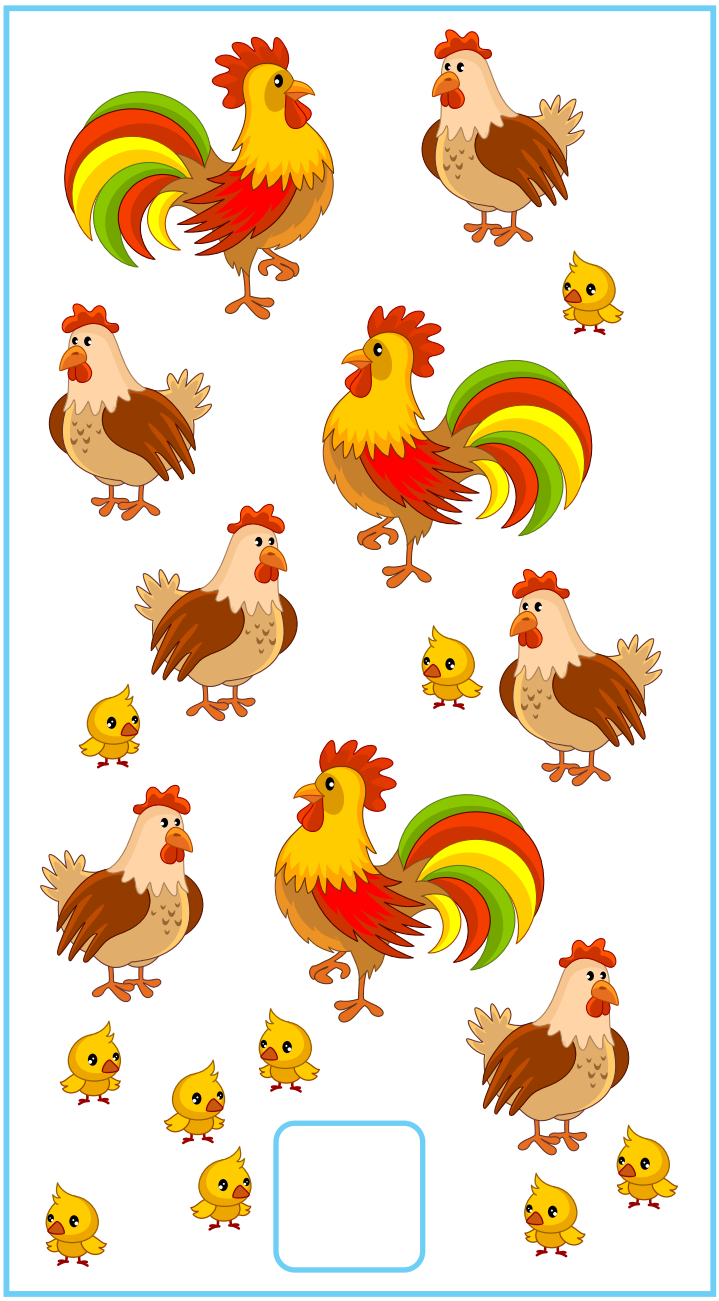

Copyright © 2018 Kids Academy Company. All rights reserved

Get more worksheets at www.kidsacademy.mobi