Comparing Number Representations

Compare numbers in each pair and circle the correct symbol, > greater than, < less than, = equal.

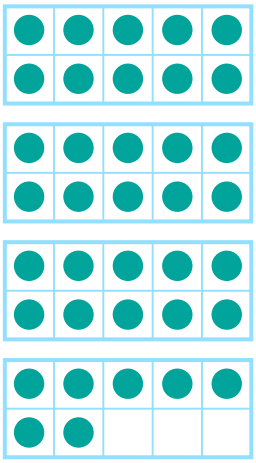

> = <

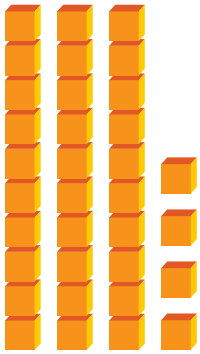

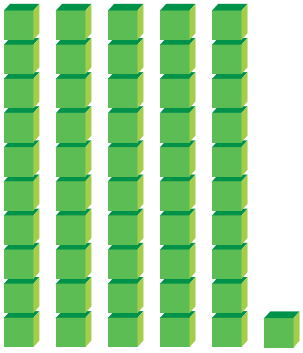

> = <

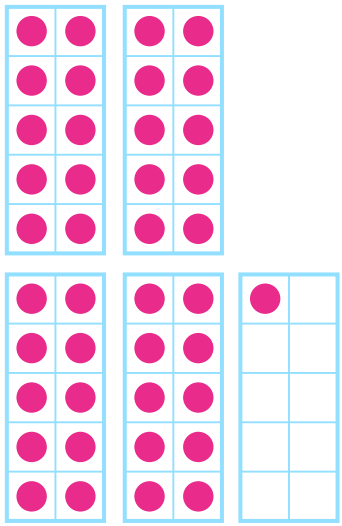

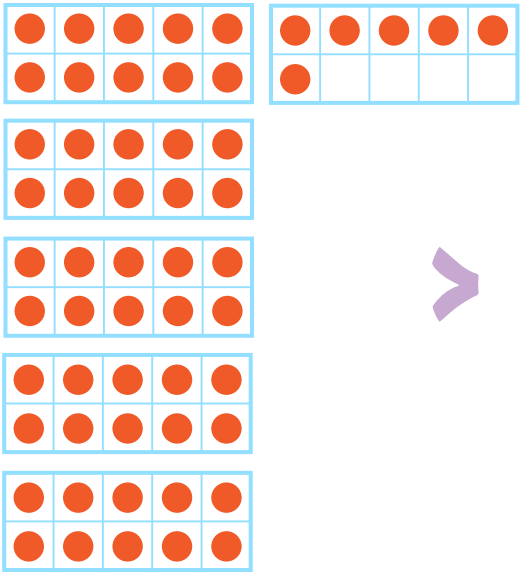

> = <

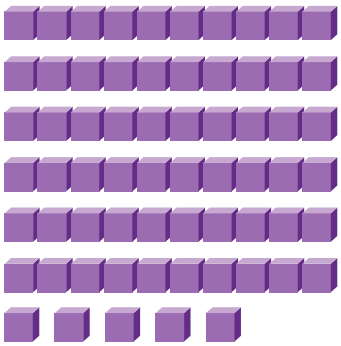

Copyright © 2018 Kids Academy Company. All rights reserved

Get more worksheets at www.kidsacademy.mobi