Counting with Drawings

Read the word problems. Which of the pictures matches the problem? Check the correct picture, then circle the answer to the problem.

There are 7 oranges and 4 apples on a plate. How many pieces of fruit are there in all?

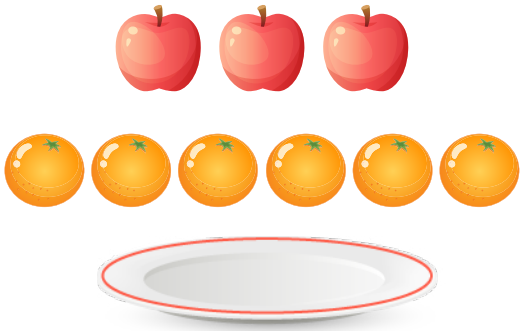

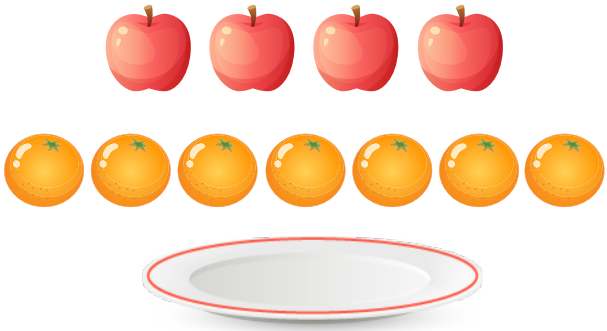

9 10 11

There were 15 flowers. Mary picked 5 flowers for her mom. How many flowers are left?

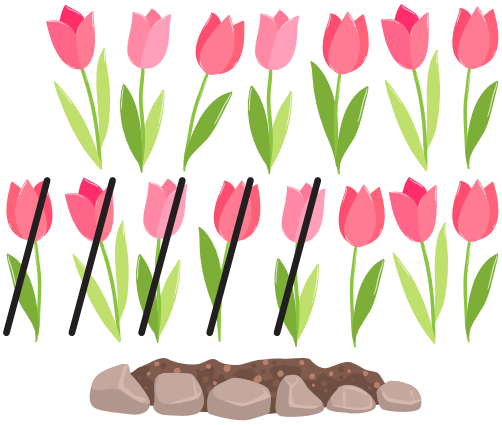

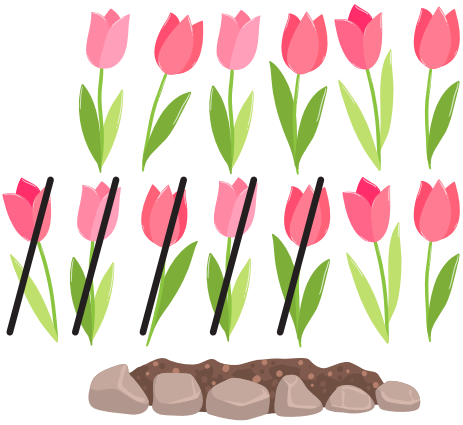

8 10 5

Copyright © 2018 Kids Academy Company. All rights reserved

Get more worksheets at www.kidsacademy.mobi