DOUBLE FACTS: Total Matching. Part II

Solve the equations below.

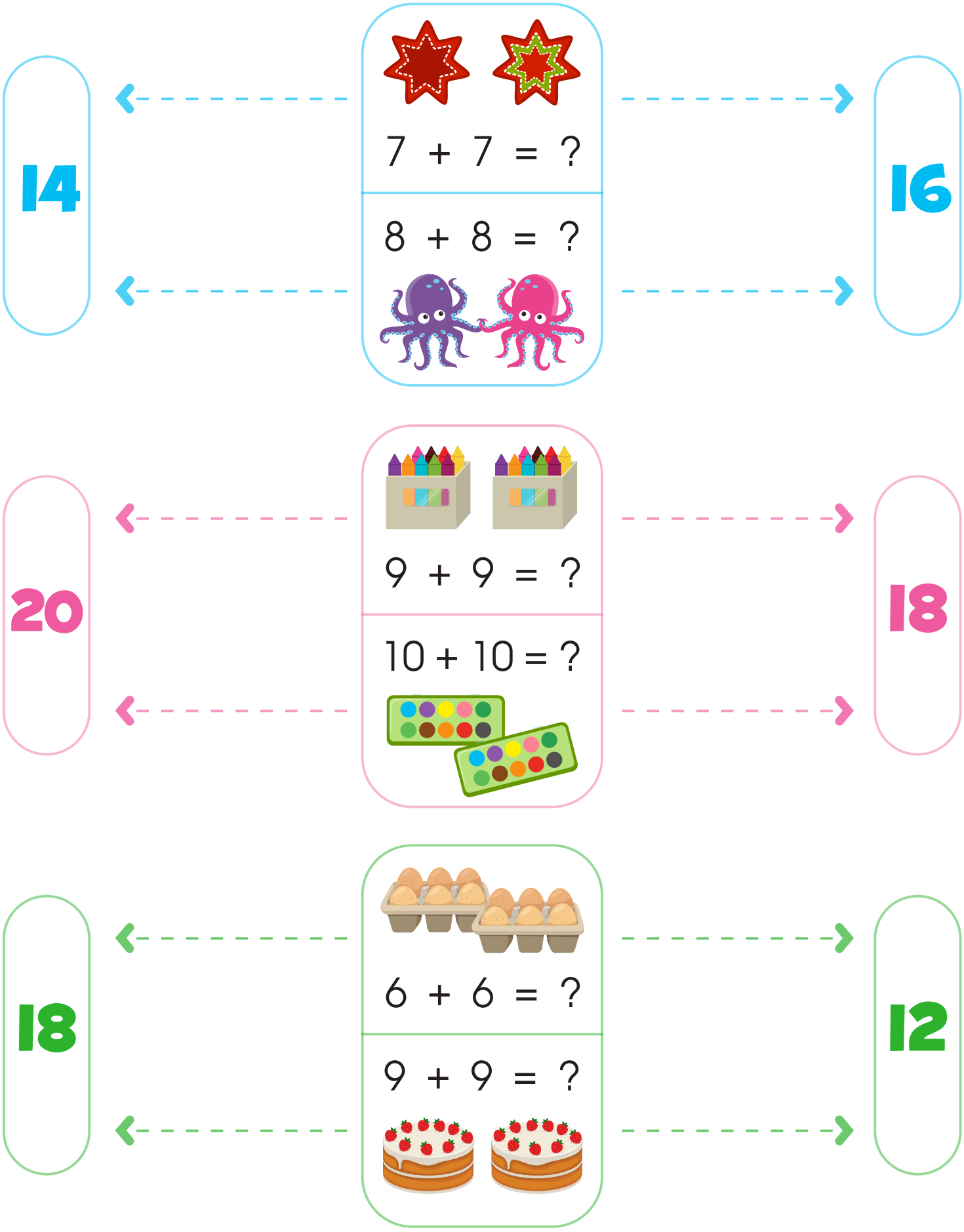

Trace on the dotted line to the correct total.

Copyright © 2017 Kids Academy Company. All rights reserved