Let's Trade Tens

Answer the questions. Check the correct answers.

Which group of flowers can a 10-flower bouquet be traded for?

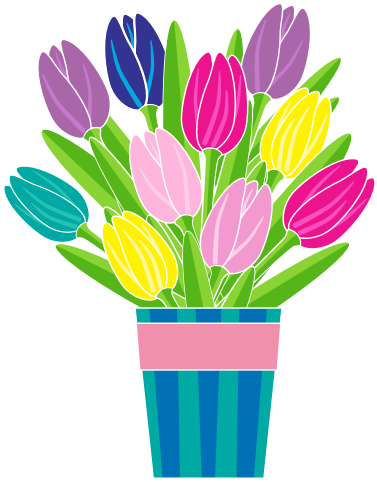

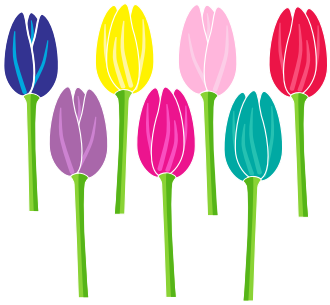

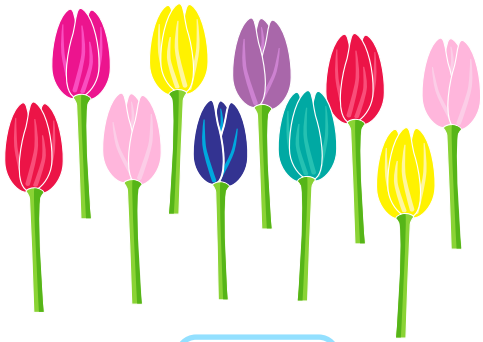

Which group of segments can a 10-segment orange be traded for?

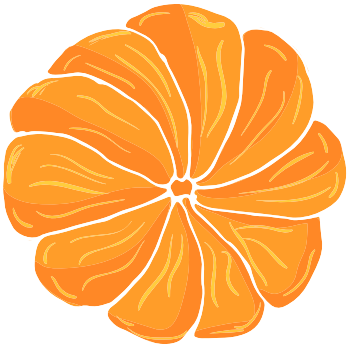

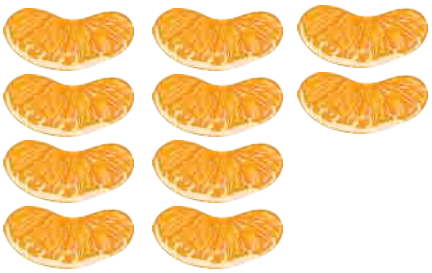

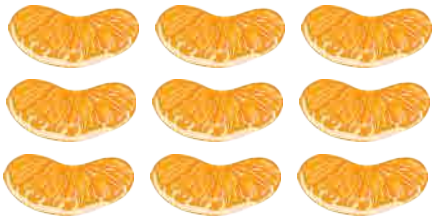

Which group of cubes can a 10-cube tower be traded for?

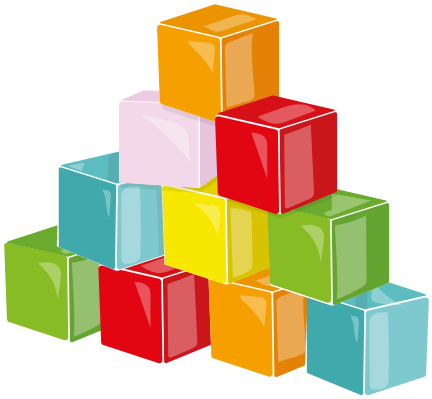

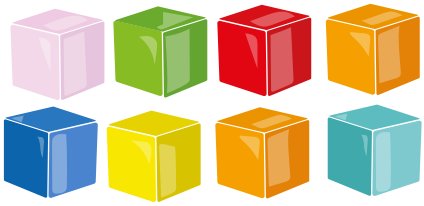

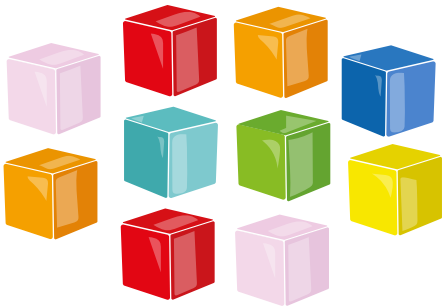

Copyright © 2018 Kids Academy Company. All rights reserved

Get more worksheets at www.kidsacademy.mobi