MAKING A GRAPH: Flowers

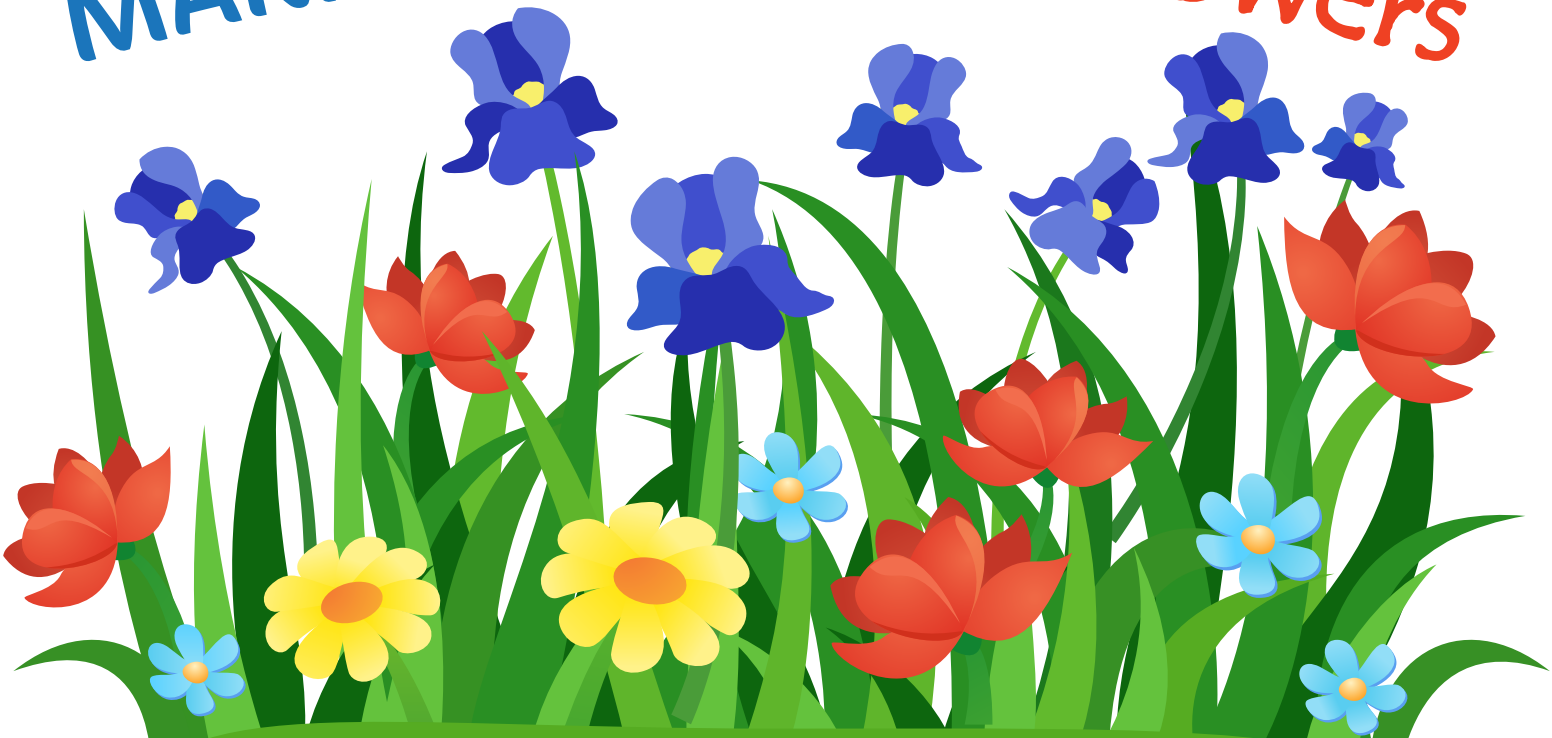

Make a graph of the flowers you see.
Follow the example. Check the correct number of boxes for each type of flowers.

	√	√						
	1	2	3	4	5	6	7	8

Copyright © 2018 Kids Academy Company. All rights reserved

Get more worksheets at www.kidsacademy.mobi