Place Value: Assessment 1

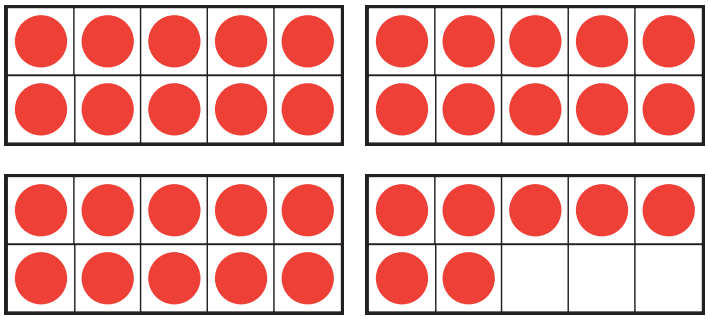

Check the number represented by the ten frames.

27 47 37

Check the picture that represents the number 52.

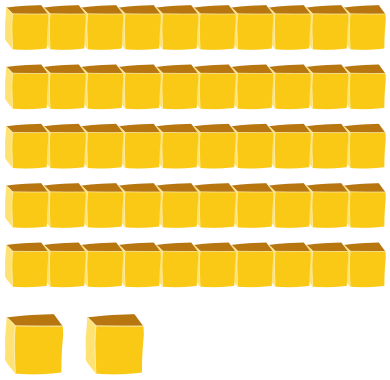

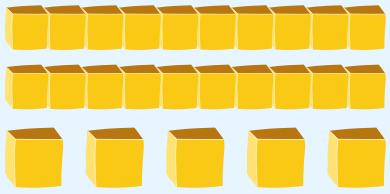

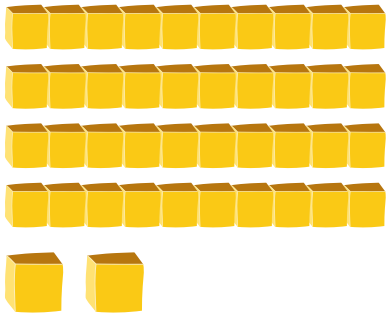

Check all the pictures that show a group of ten.

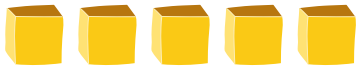

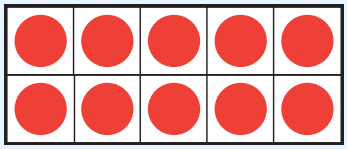

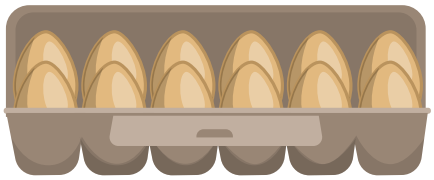

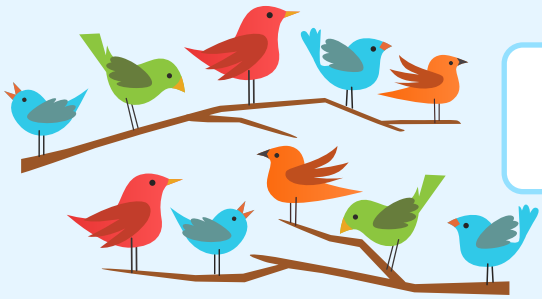

Check the number represented by the picture.

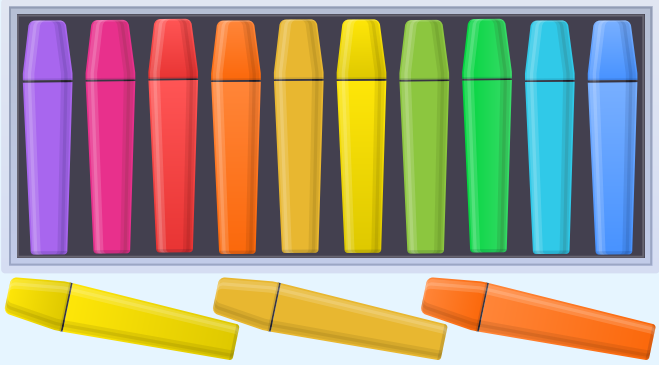

31 13 12

Copyright © 2018 Kids Academy Company. All rights reserved

Get more worksheets at www.kidsacademy.mobi