Enrichment: 2 Step Word Problems

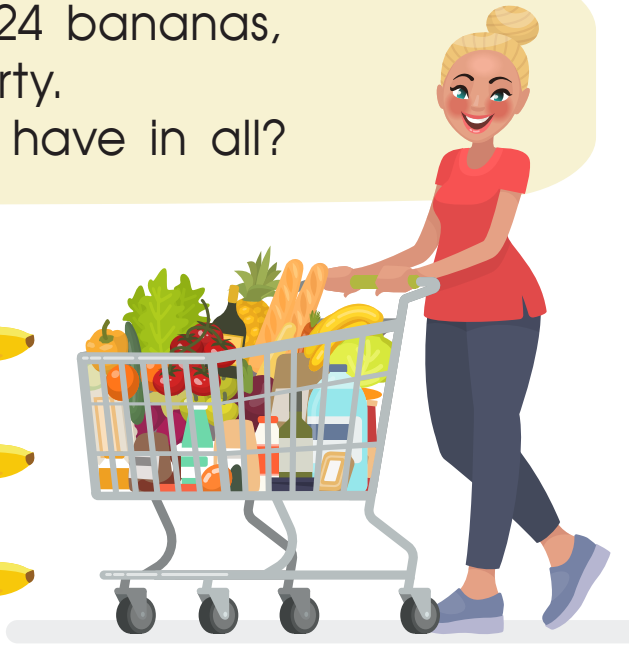

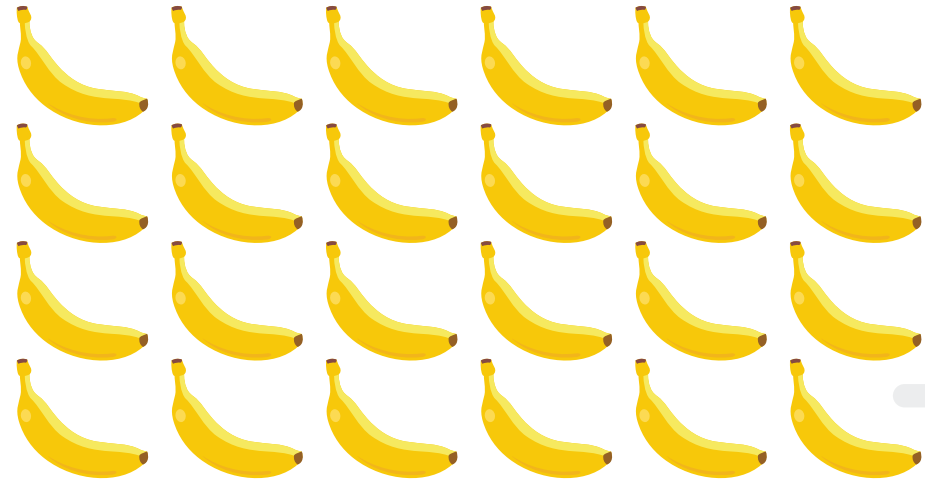

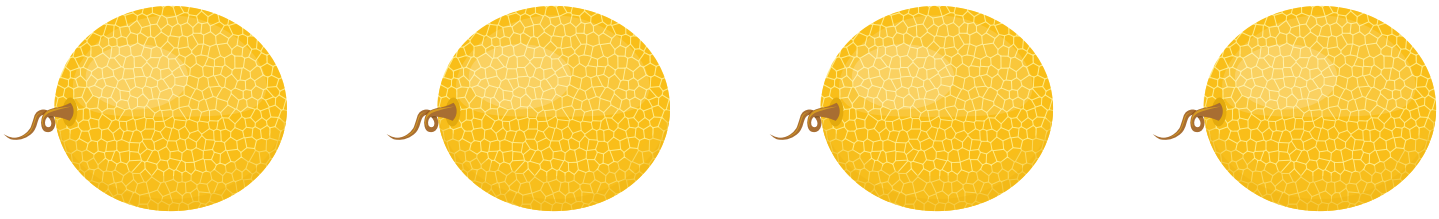

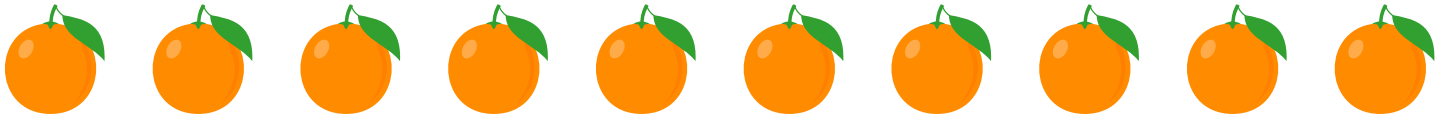

Read the word problem below.
Check the correct equation. Circle the answer.

At the grocery store, Mom bought 24 bananas, 4 melons, and 10 oranges for a party.
How many pieces of fruit does she have in all?

24+10+2=?

24+4+10=?

39

38

36

Copyright © 2019 Kids Academy Company. All rights reserved

Get more worksheets at www.kidsacademy.mobi