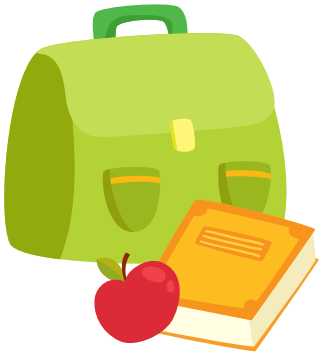

Equal Groups: Assessment 1

KIDS ACADEMY

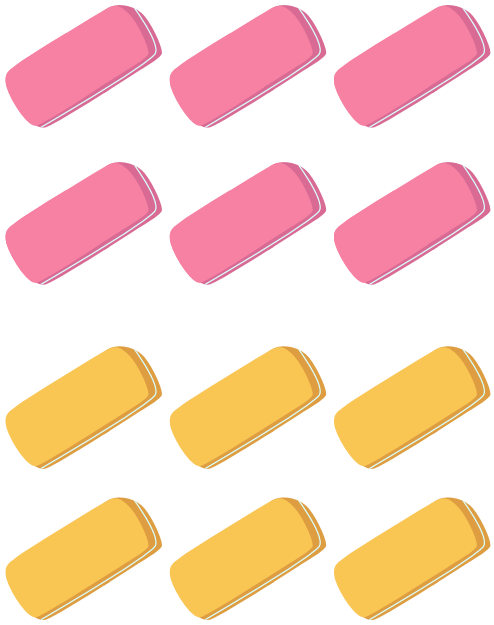

Count the school supplies in each picture and underline the matching number sentence.
Then check if the total number is odd or even.

6 + 6 | 6 + 7 | 12 + 12

odd

even

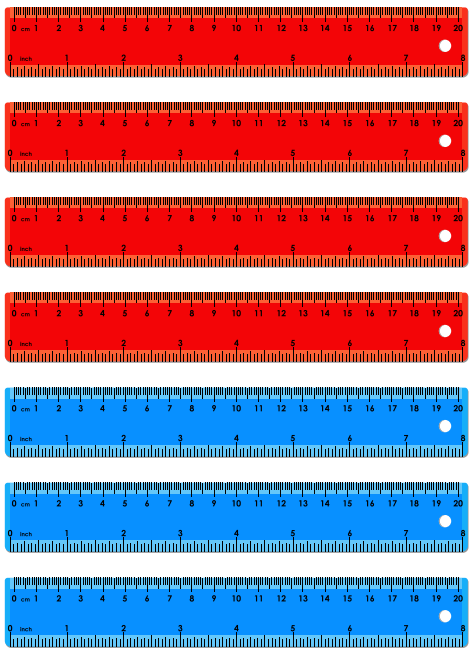

3 + 3 | 4 + 3 | 4 + 4

odd

even

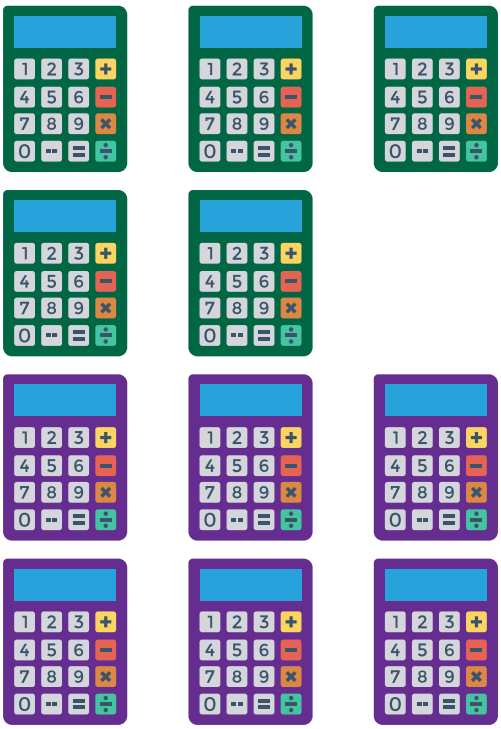

5 + 5 | 5 + 6 | 6 + 6

odd

even

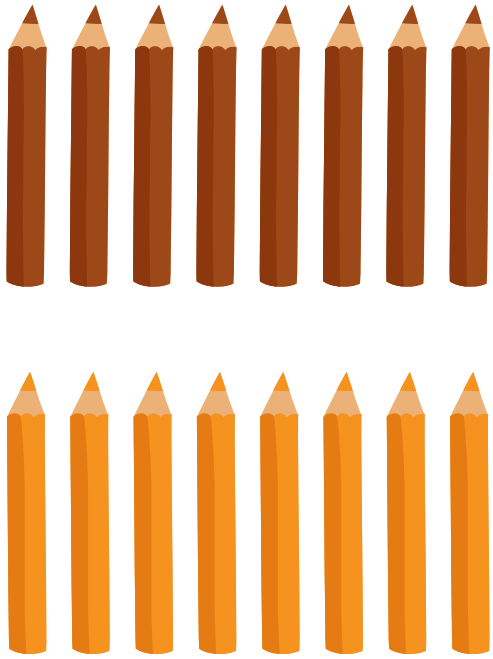

7 + 7 | 7 + 8 | 8 + 8

odd

even

Copyright © 2019 Kids Academy Company. All rights reserved

Get more worksheets at www.kidsacademy.mobi