Subtracting Numbers: MUSIC

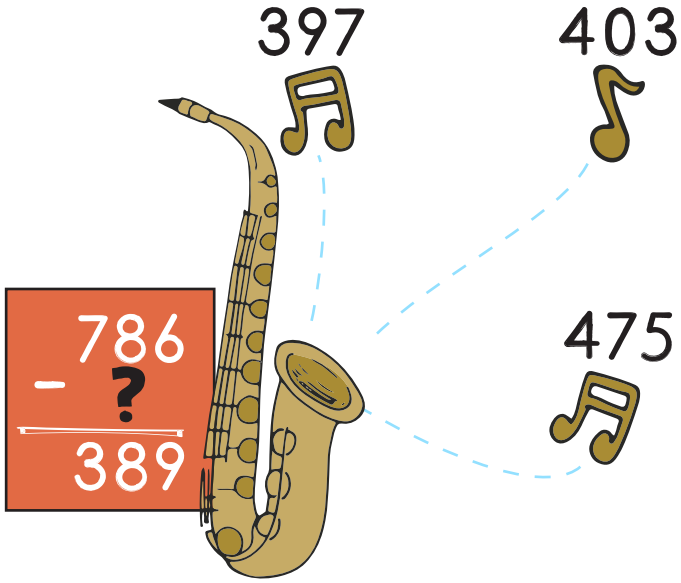

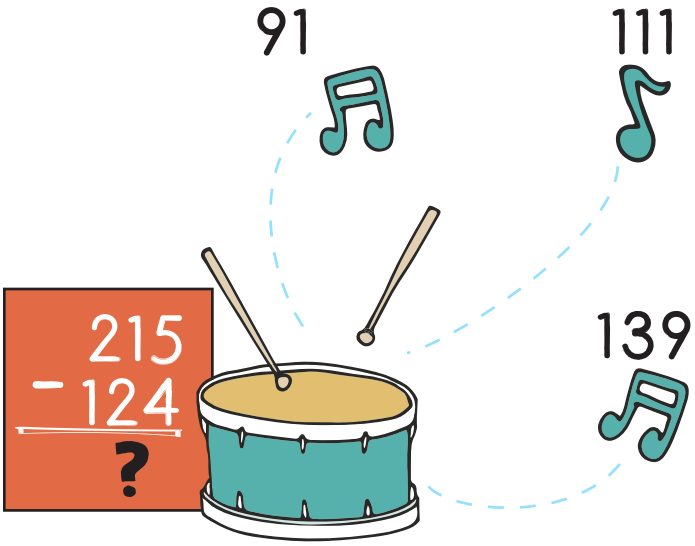

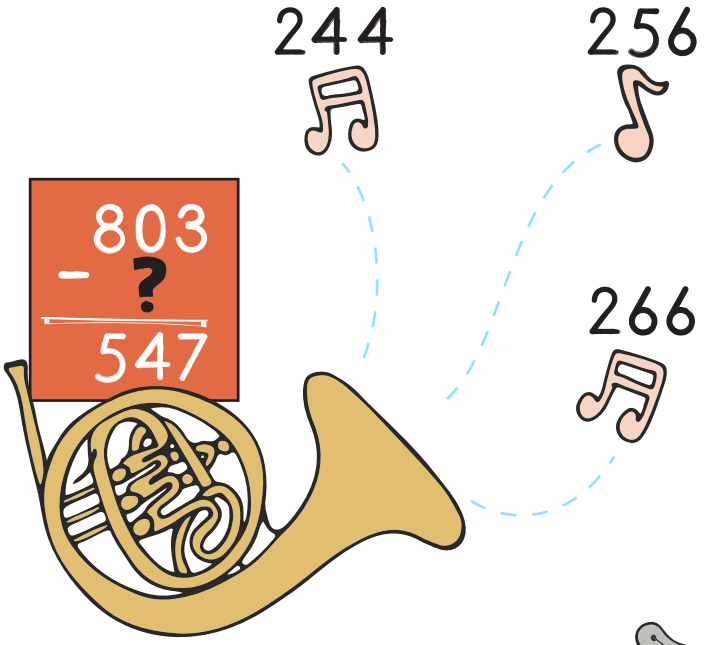

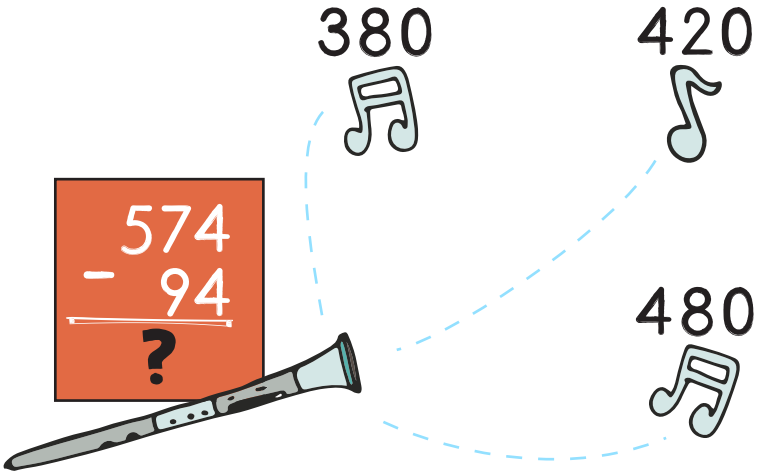

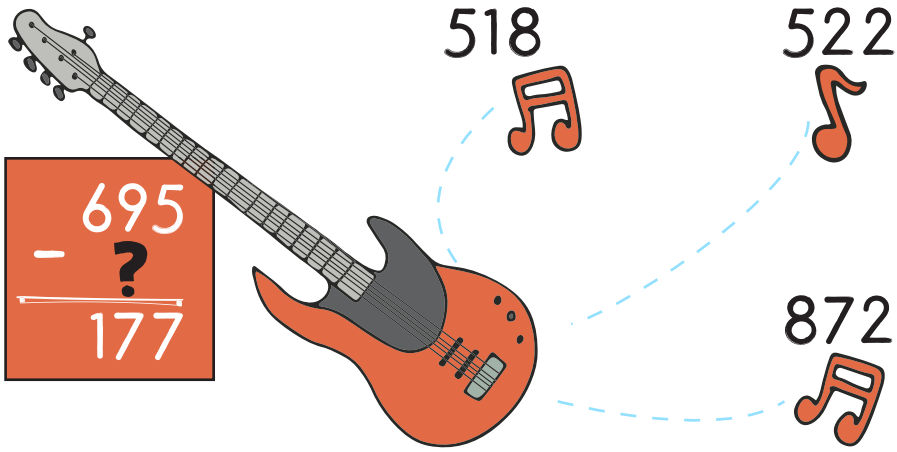

Find the musical note that makes the subtraction sentence true. Trace on the dotted line to the correct answer.

Copyright © 2018 Kids Academy Company. All rights reserved

Get more worksheets at www.kidsacademy.mobi