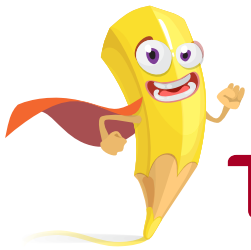

Slice It into Thirds and Fourths

1. Check the shape that shows **thirds**.

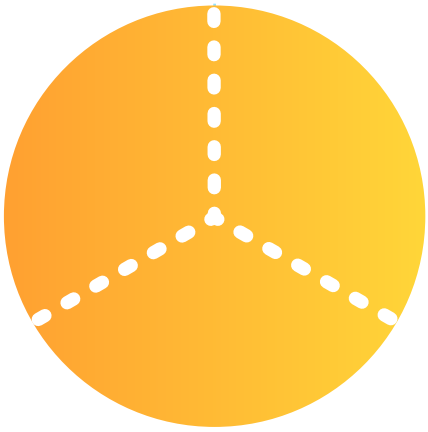

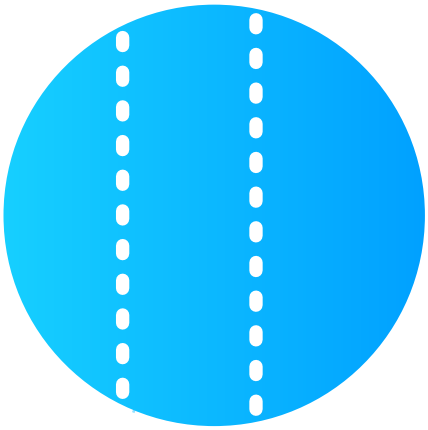

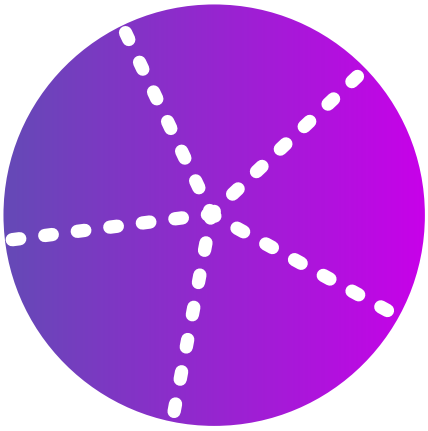

2. Check the shapes that show **fourths**.
Look for more than 1 shape!

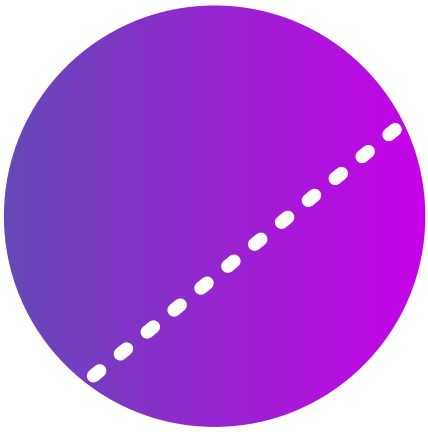

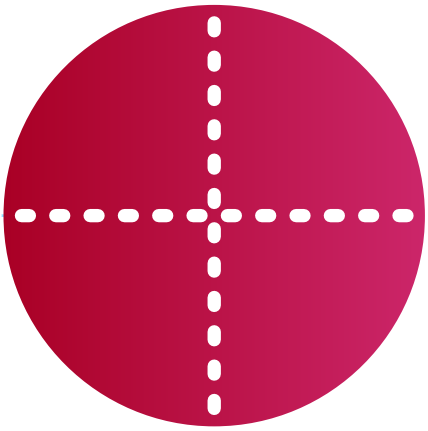

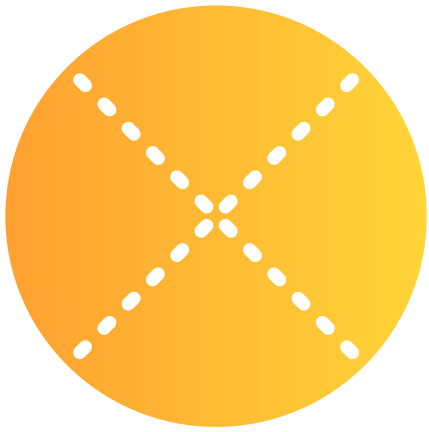

Copyright © 2019 Kids Academy Company. All rights reserved

Get more worksheets at www.kidsacademy.mobi