Chapter 1: Place Value

Assessment Part 2

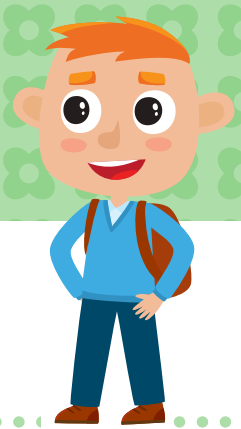

Which group of tens can you trade for a 100?
Check the correct answers.

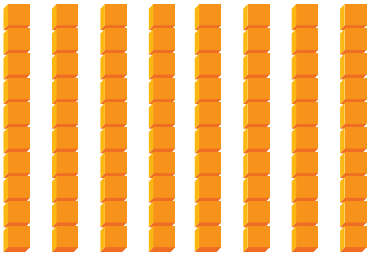

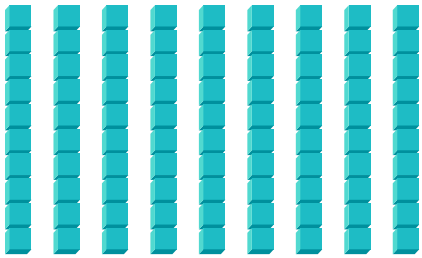

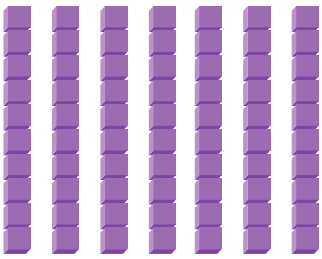

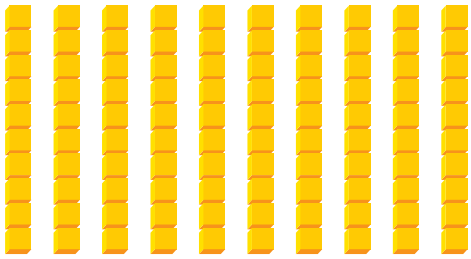

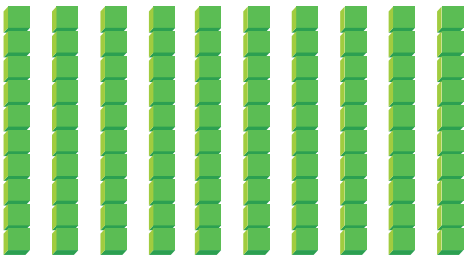

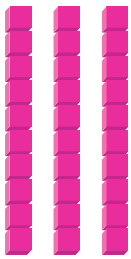

Which number is correctly written in another form?
Check the correct answers.

45

5+5 | 45+5 | 30+5 | 40+5

90+2

22 | 92 | 102 | 112

Copyright © 2018 Kids Academy Company. All rights reserved

Get more worksheets at www.kidsacademy.mobi