Base Blocks: Part 1

Use the models to add. Circle the correct total on the right.

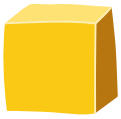

= 1

1 cube

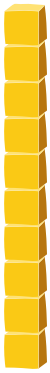

= 10

1 long

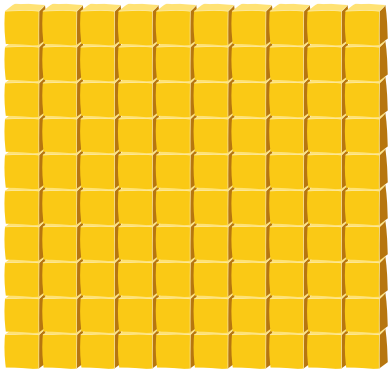

= 100

1 flat

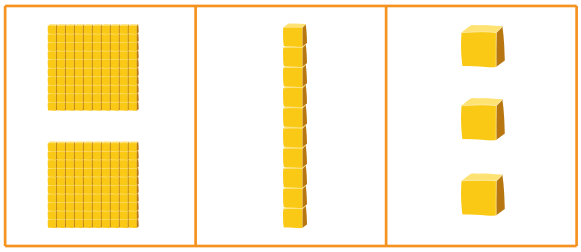

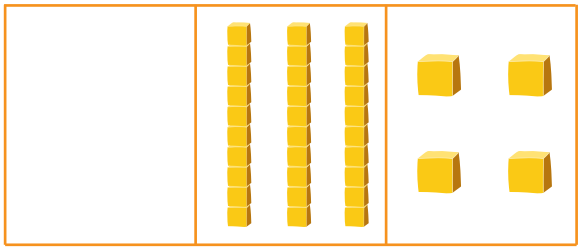

213 + 34 = ___

213

+

34

a.245 b.247

c.166 d.267

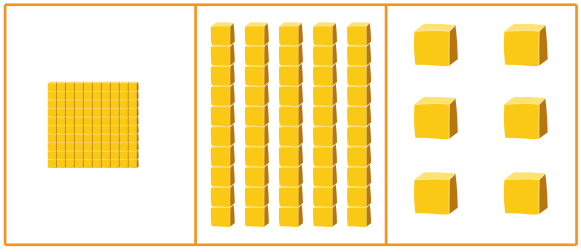

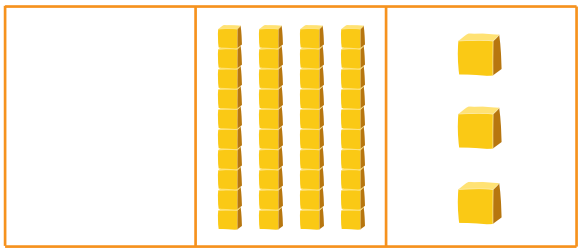

156 + 43 = ___

156

+

43

a.199 b.209

c.180 d.219

Copyright © 2017 Kids Academy Company. All rights reserved

Get more worksheets at www.kidsacademy.mobi