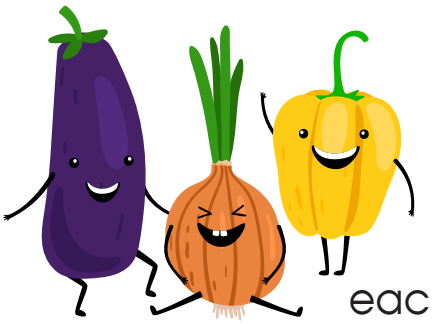

Divide up the Garden

Trace on the dotted line to connect each array to the matching division equation.

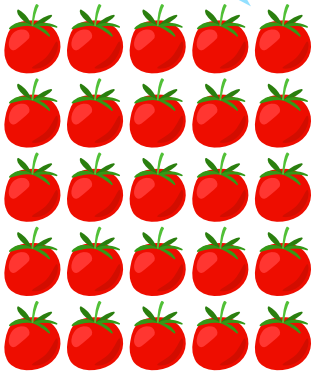

24 / 4 = 6

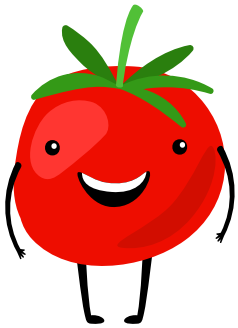

25 / 5 = 5

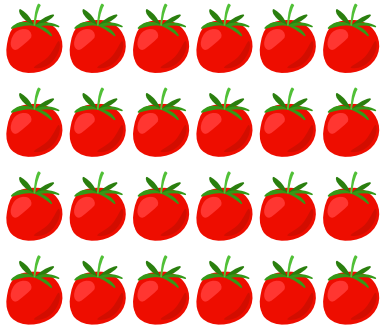

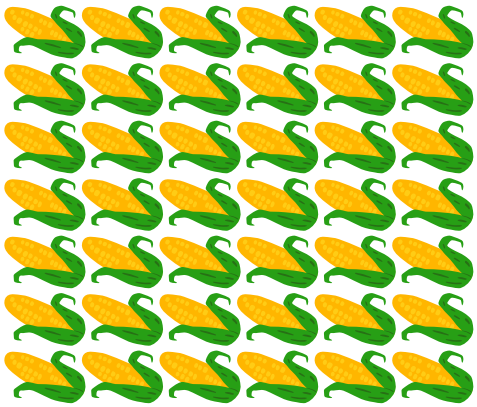

42 / 7 = 6

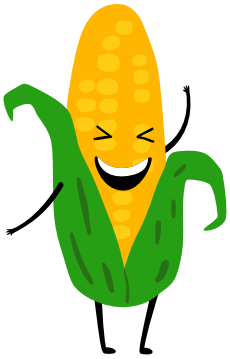

21 / 3 = 7

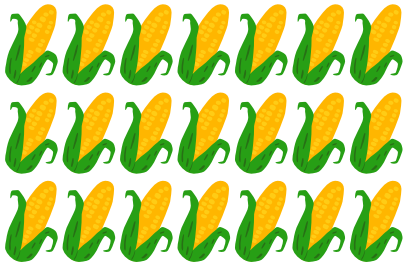

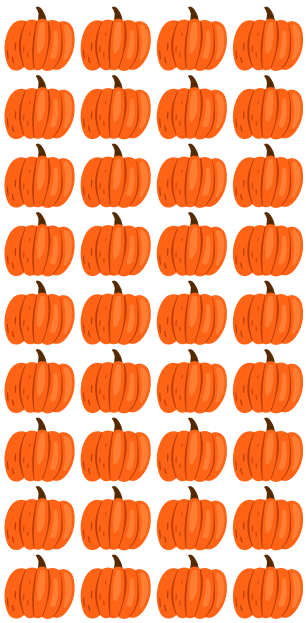

27 / 9 = 3

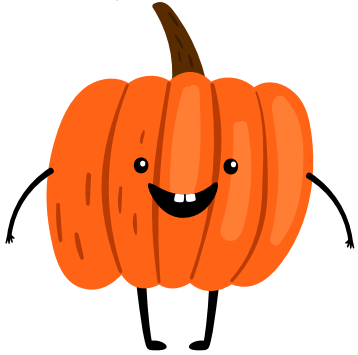

36 / 4 = 9

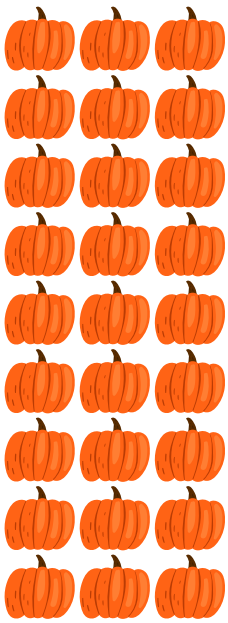

Copyright © 2019 Kids Academy Company. All rights reserved

Get more worksheets at www.kidsacademy.mobi