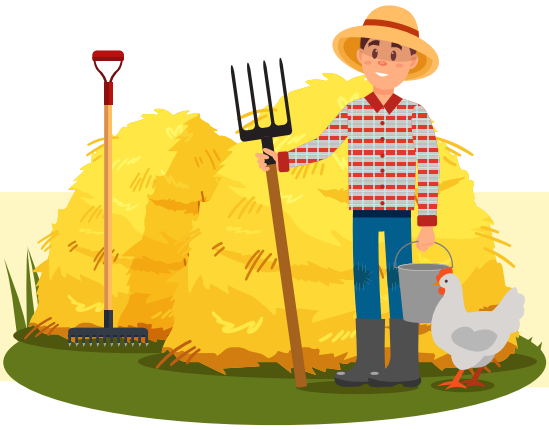

Farm Area

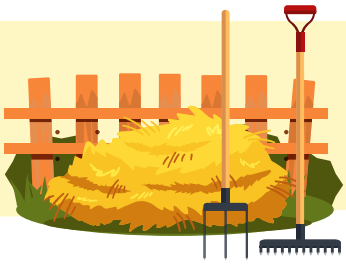

Count the hay bales to find out the area.
Circle the correct number.

2 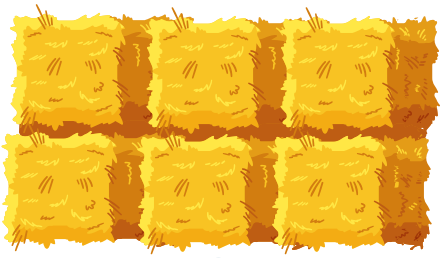 3

2 6 10

3 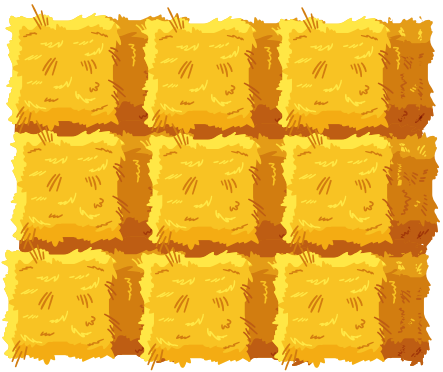 3

3 6 9

3 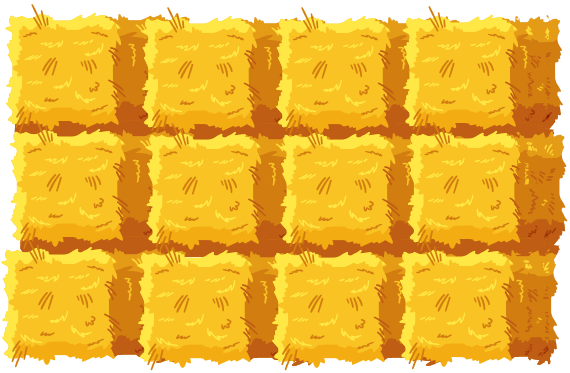 4

3 6 12

2 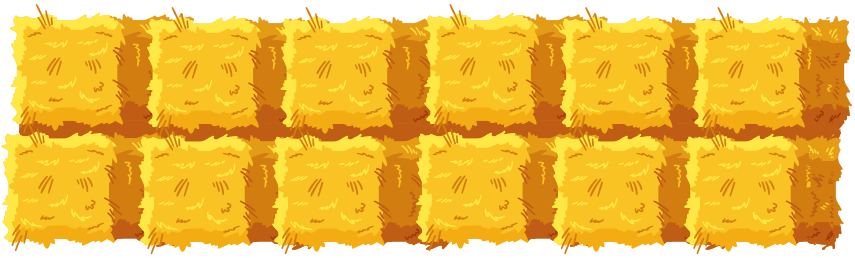 6

4 12 2

Copyright © 2019 Kids Academy Company. All rights reserved

Get more worksheets at www.kidsacademy.mobi