MATCHING FRACTIONS

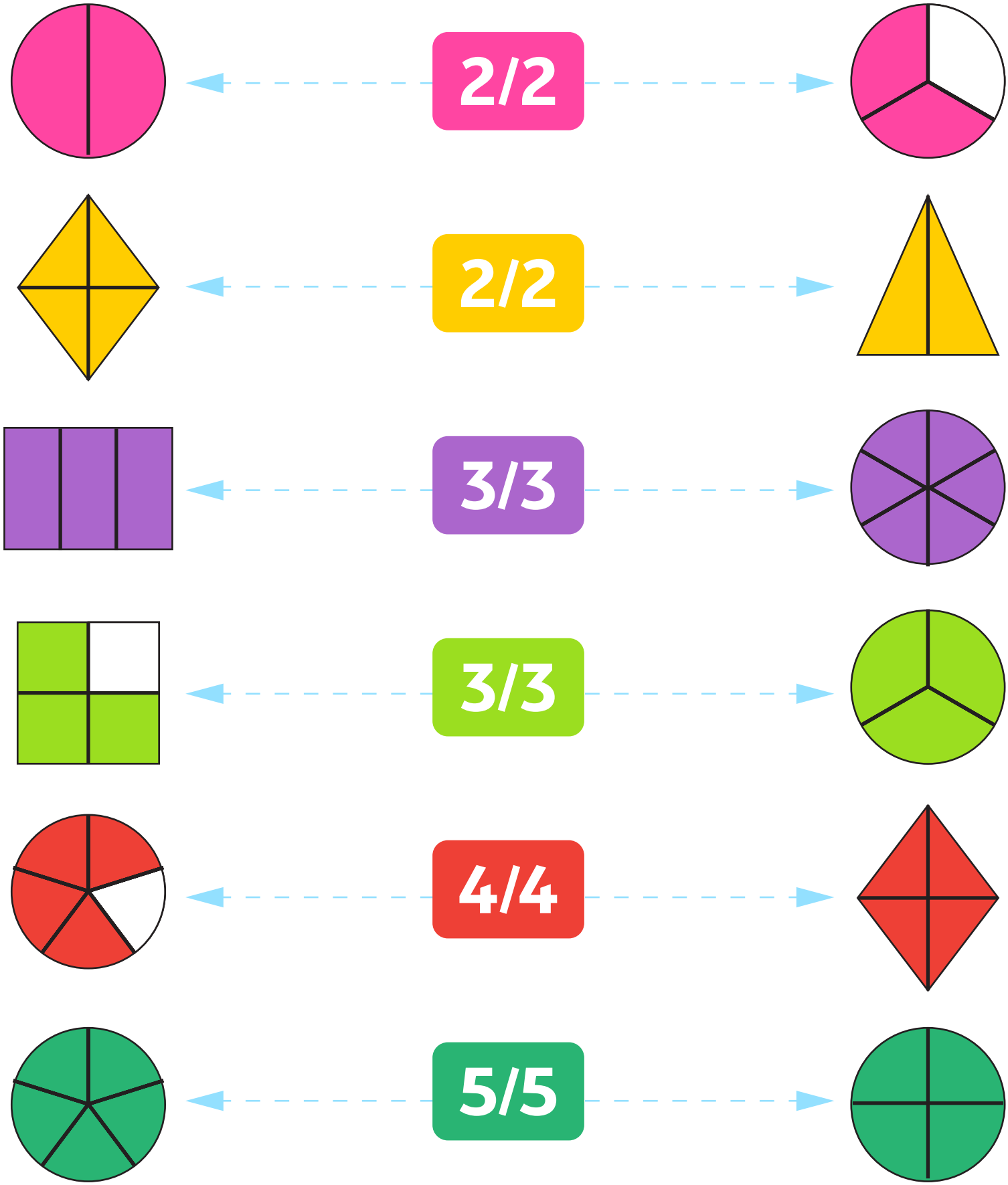

Match each fraction with the shape that correctly represents that fraction. Trace on the dotted lines.

Copyright © 2018 Kids Academy Company. All rights reserved

Get more worksheets at www.kidsacademy.mobi