Base 10 Blocks: Part 2

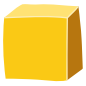

Circle the number that is shown by base-10 blocks. Then, check the box with the number correctly shown in expanded form.

= 1

1 cube

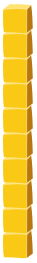

= 10

1 long

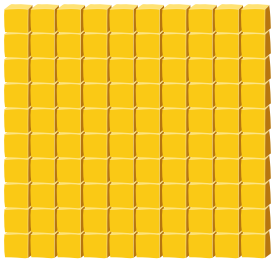

= 100

1 flat

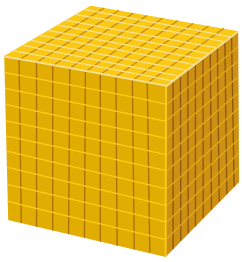

= 1000

1000 cubes

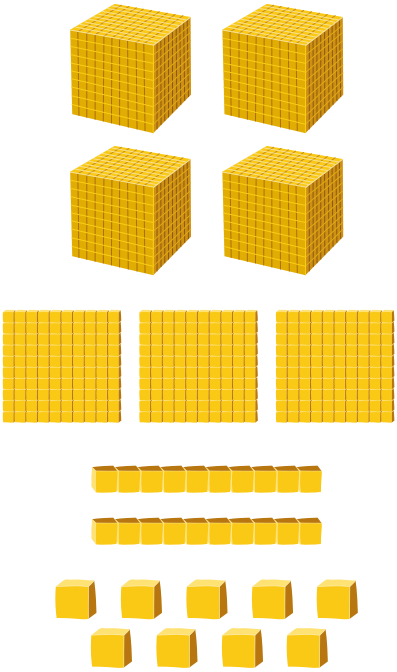

3428 4327 4329

439

☐ 4000+300+20+7

☐ 4000+300+20+9

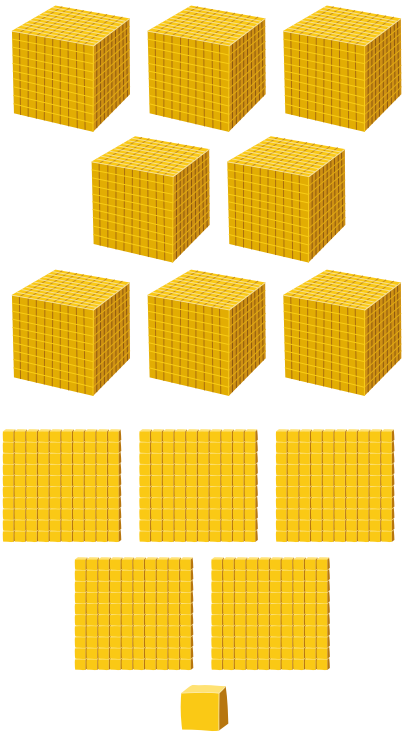

851 8501 8500

8001

☐ 8000+500+1

☐ 8000+50+1

Copyright © 2018 Kids Academy Company. All rights reserved

Get more worksheets at www.kidsacademy.mobi