Multiplication: Tea Party

How many objects are there in total? Skip count to multiply.
You can use the number lines to help!
Check the correct answers.

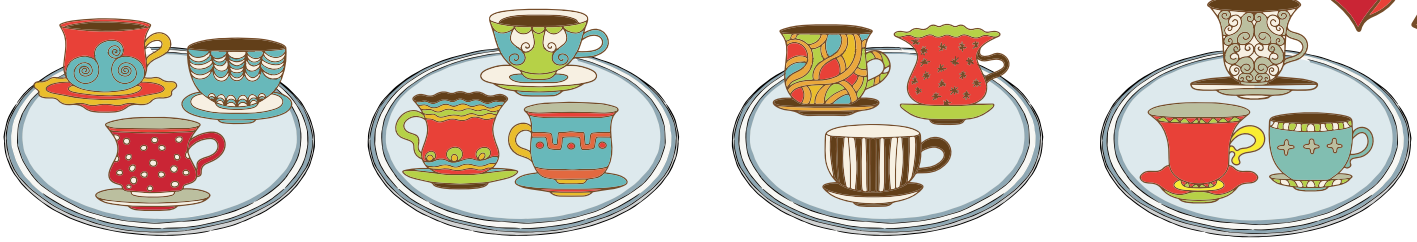

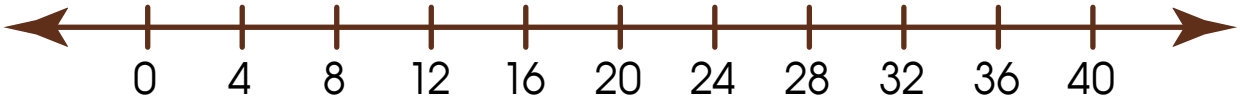

3×4

15 12 18

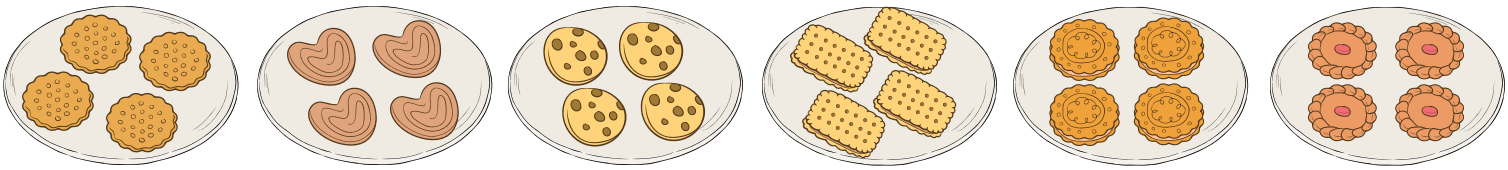

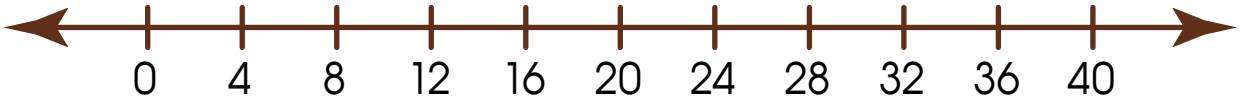

4×6

28 20 24

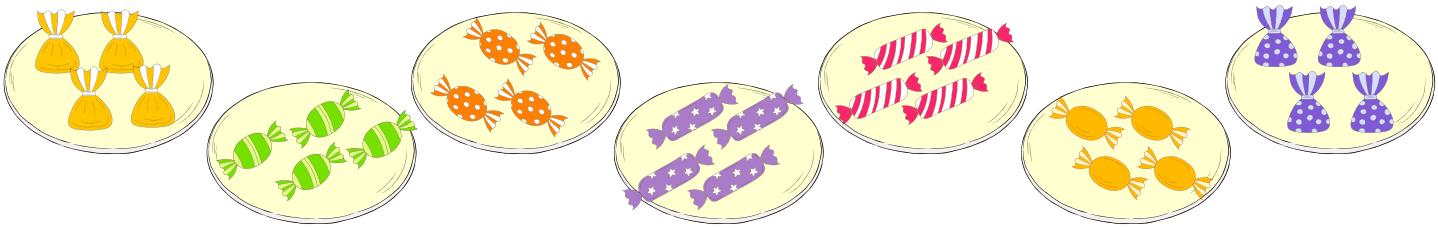

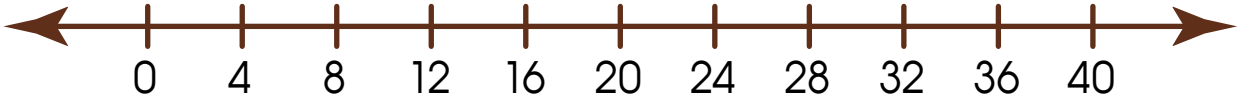

4×7

28 35 45

Copyright © 2018 Kids Academy Company. All rights reserved

Get more worksheets at www.kidsacademy.mobi