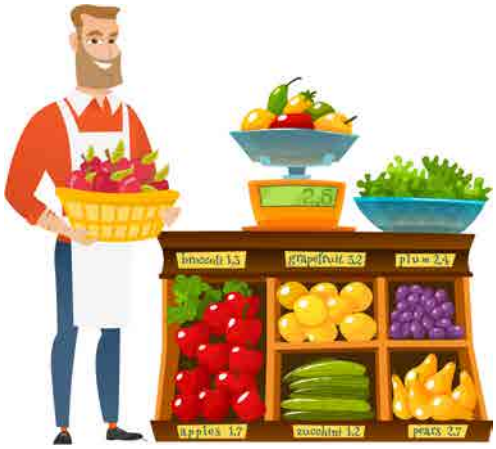

Multiplication: At the Market

Look at the multiplication problem. Circle the array that represents the problem

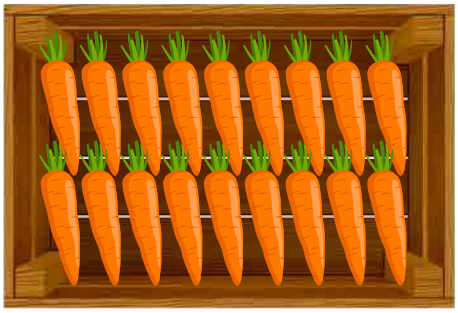

2x9

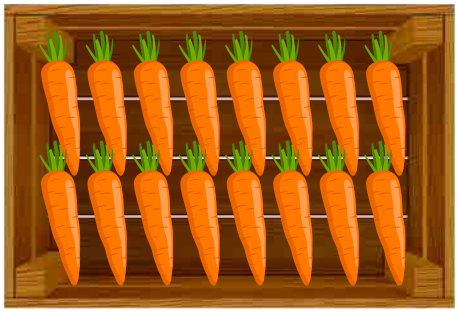

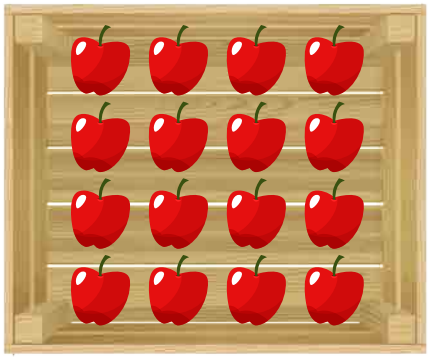

4x5

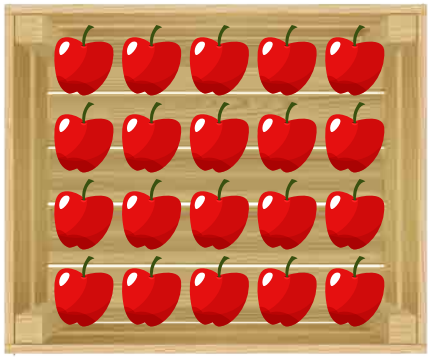

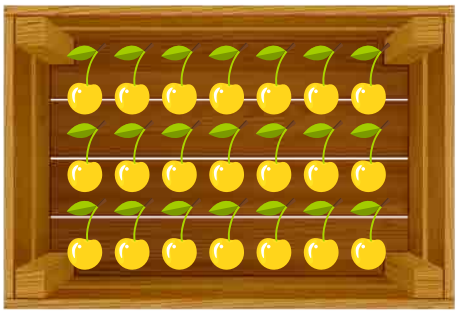

6x3

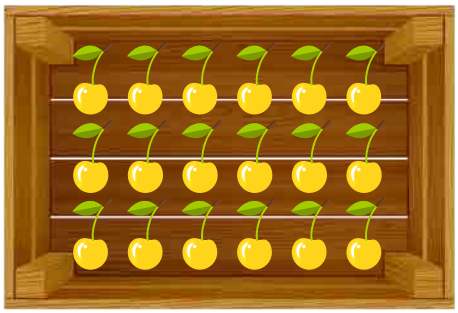

Copyright © 2018 Kids Academy Company. All rights reserved

Get more worksheets at www.kidsacademy.mobi