Fraction Matching

Trace a line to the correct visual representation of each fraction.

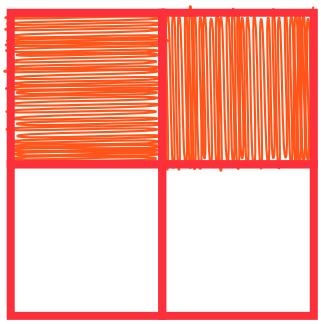

$\frac{2}{4}$

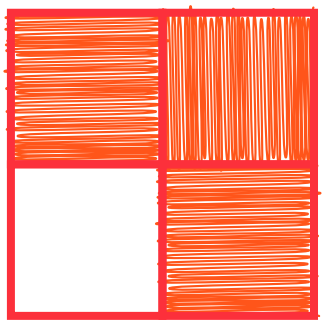

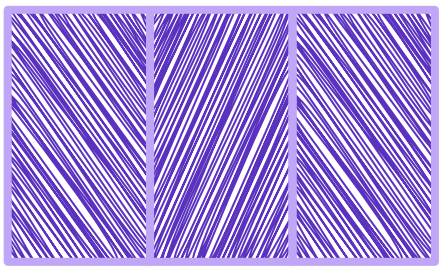

$\frac{1}{3}$

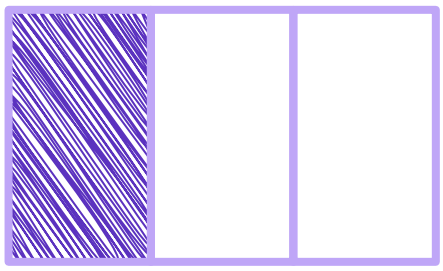

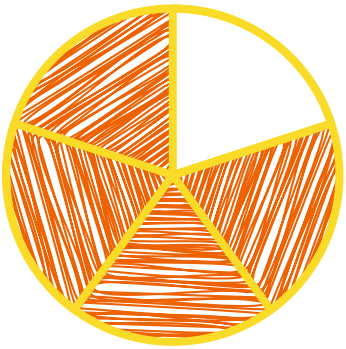

$\frac{3}{5}$

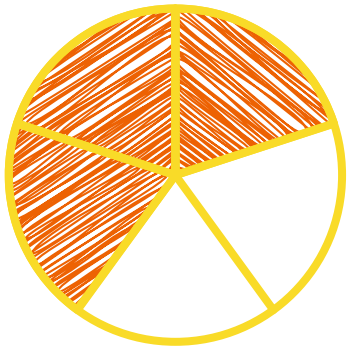

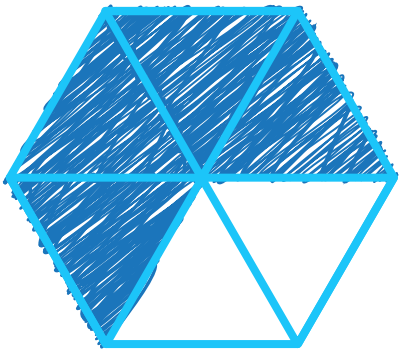

$\frac{4}{6}$

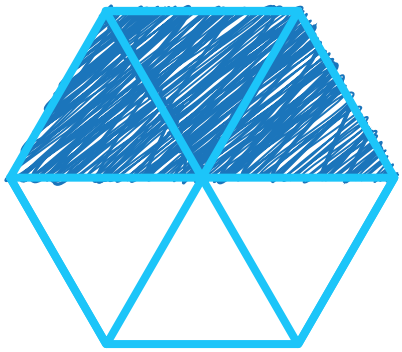

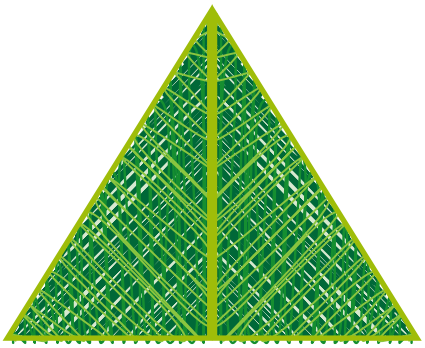

$\frac{1}{2}$

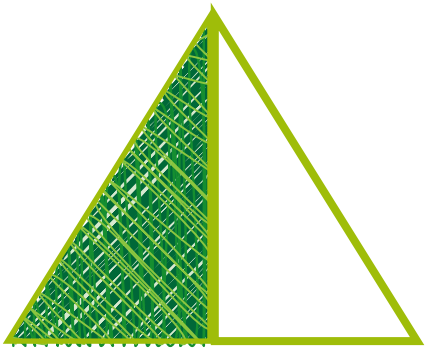

Copyright © 2018 Kids Academy Company. All rights reserved

Get more worksheets at www.kidsacademy.mobi