What Is the Numerator?

Find the numerator of the fraction by counting the total number of shaded pieces within each large square.

3

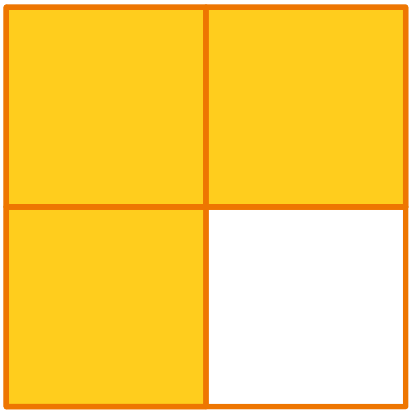

4

3

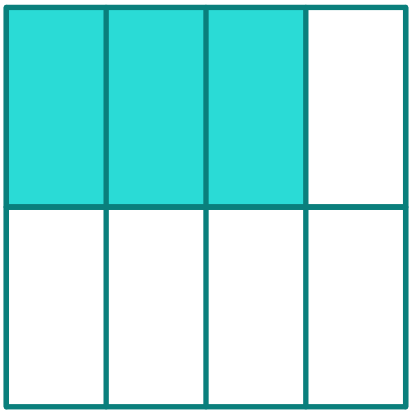

6

10

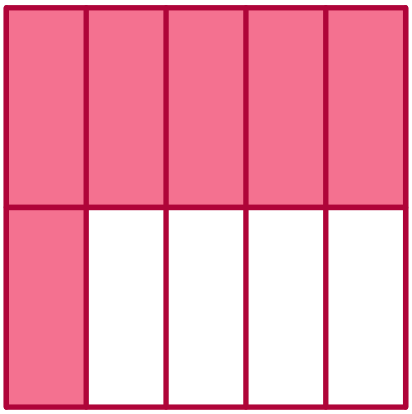

6

8

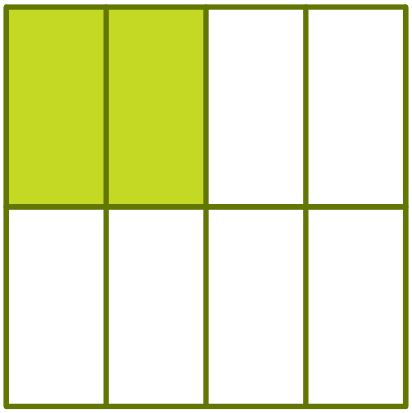

2

Copyright © 2018 Kids Academy Company. All rights reserved

Get more worksheets at www.kidsacademy.mobi