+5 Adding up with Weather

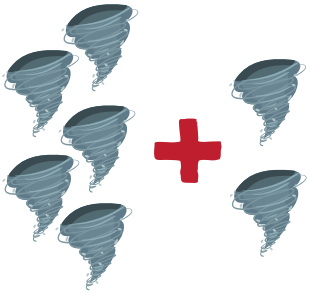

Solve the number sentence.
Trace the dotted line to the correct total.

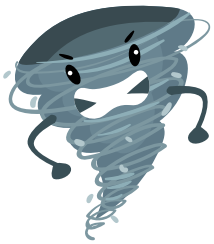

5+2=?

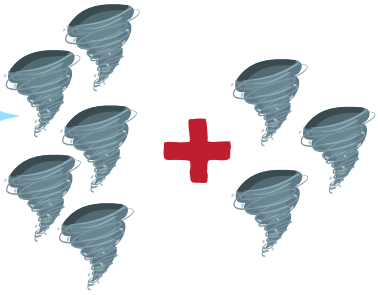

5+3=?

7

8

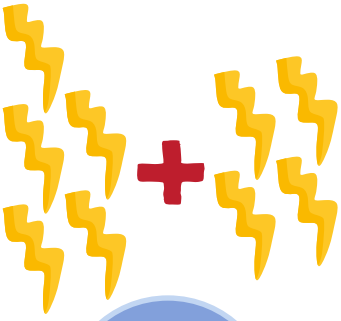

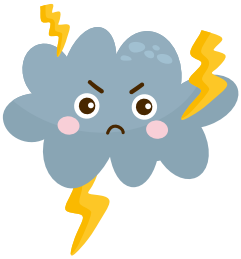

5+1=?

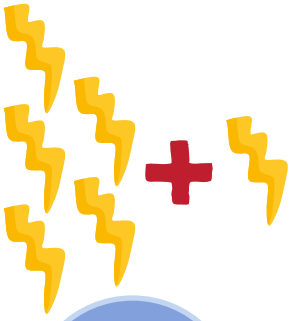

5+4=?

9

6

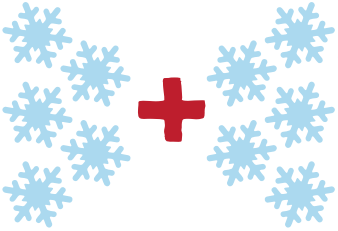

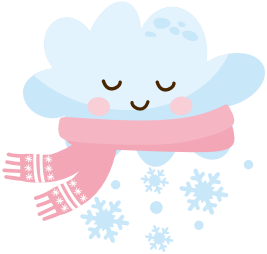

5+5=?

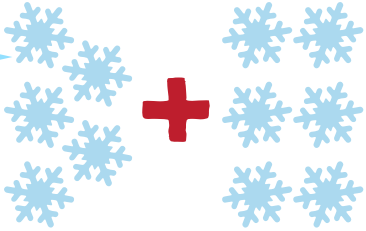

5+6=?

10

11

Copyright © 2019 Kids Academy Company. All rights reserved

Get more worksheets at www.kidsacademy.mobi