Dinosaur Pieces: +2

Circle the number that completes the number sentence.

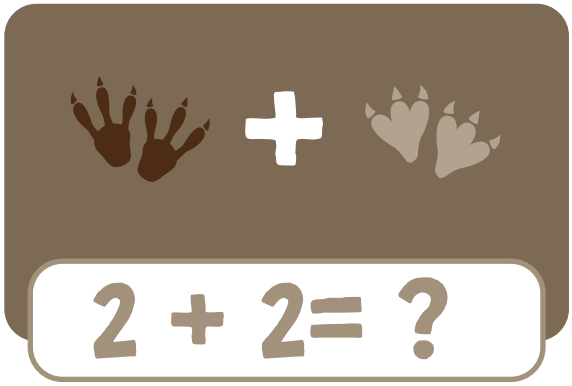

=

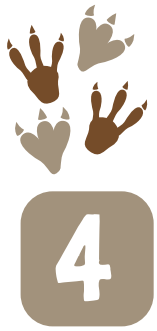

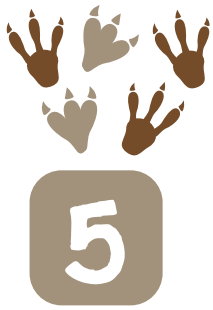

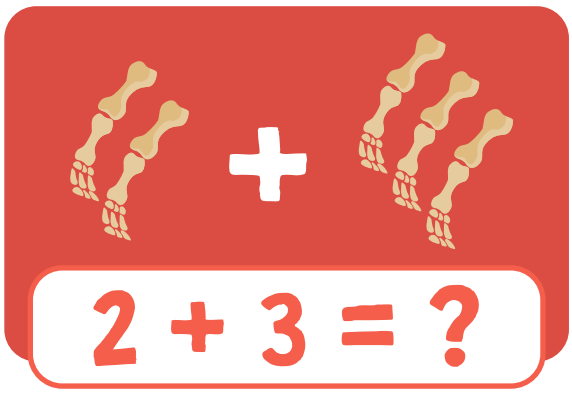

=

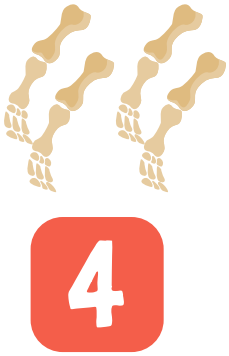

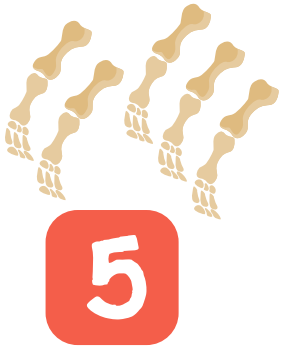

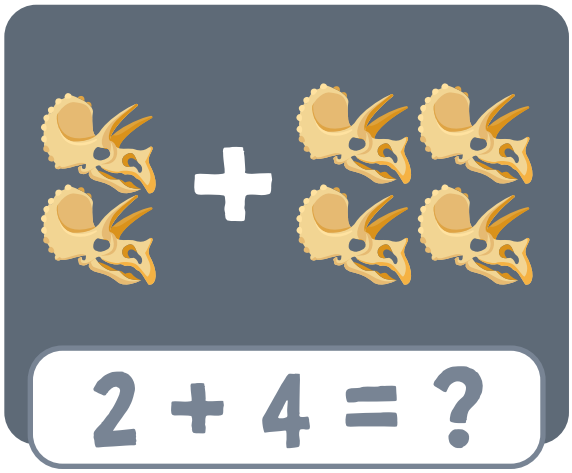

=

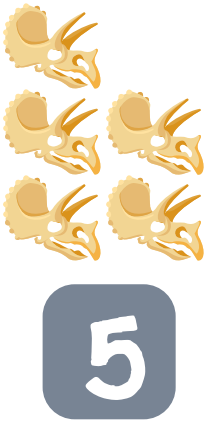

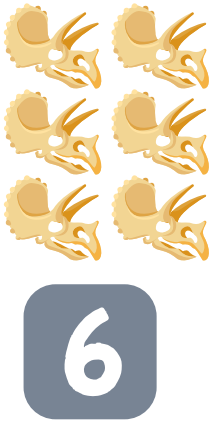

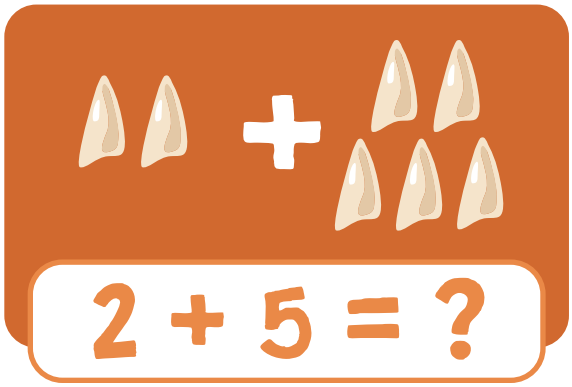

=

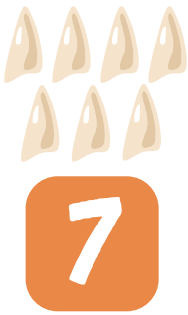

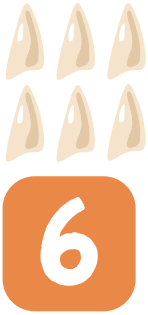

Copyright © 2019 Kids Academy Company. All rights reserved

Get more worksheets at www.kidsacademy.mobi