Fabulous Fours

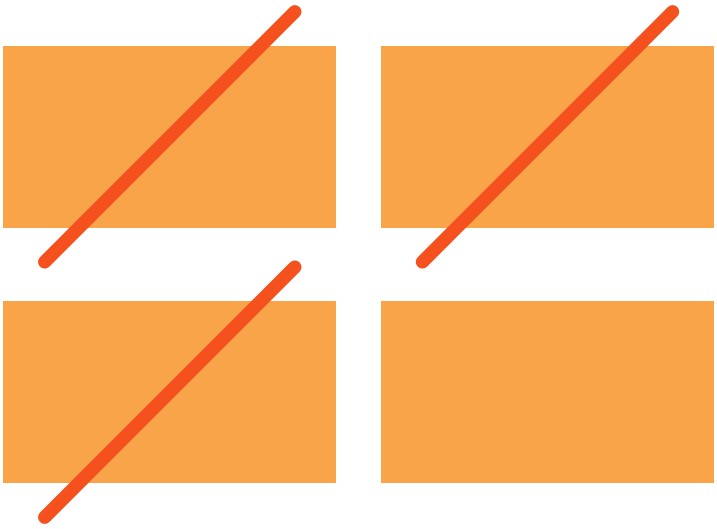

Underline the number sentence that matches the picture.

4 - 3 = 1

5 - 4 = 1

4 - 2 = 2

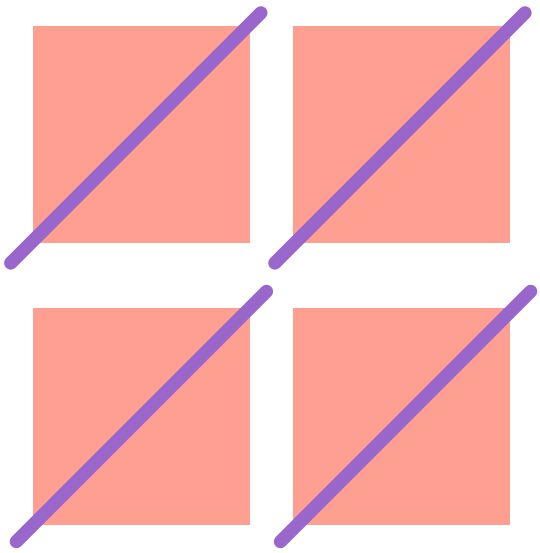

4 - 3 = 1

4 - 4 = 0

5 - 5 = 0

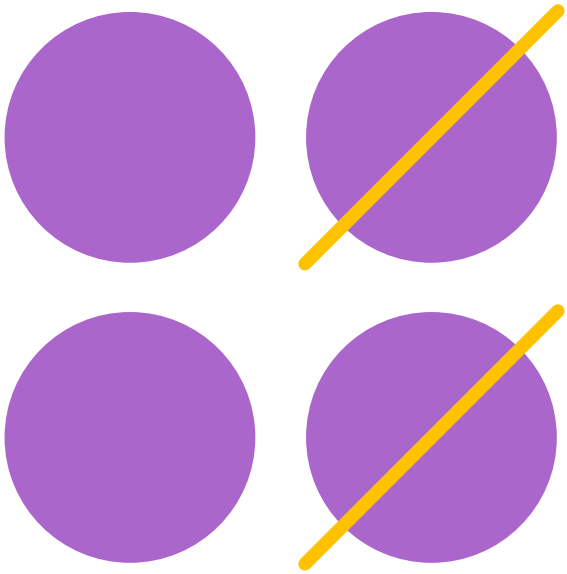

4 - 3 = 1

4 - 2 = 2

4 - 1 = 3

Copyright © 2019 Kids Academy Company. All rights reserved

Get more worksheets at www.kidsacademy.mobi