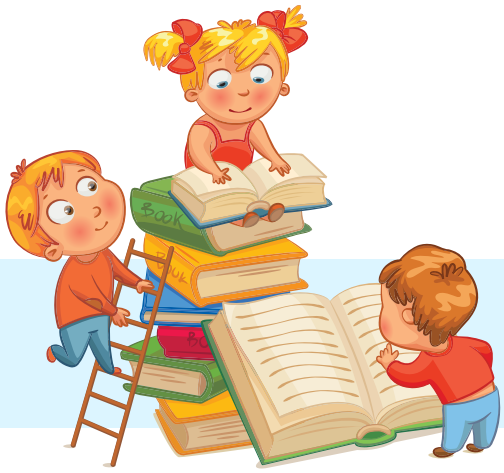

Library Book Math

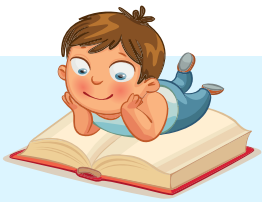

Circle the groups of books that show 1 + 3.

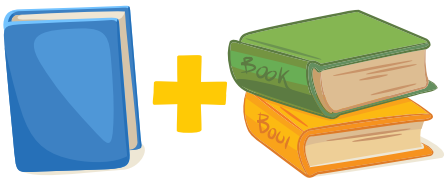

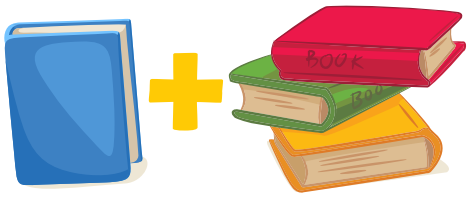

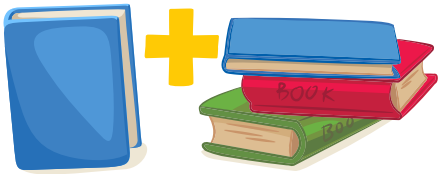

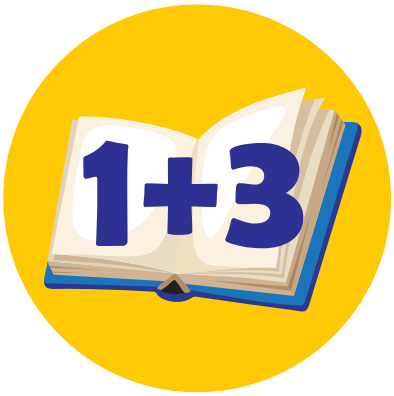

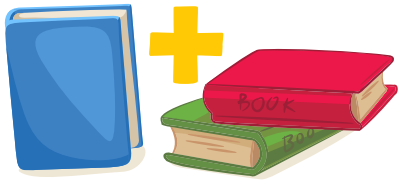

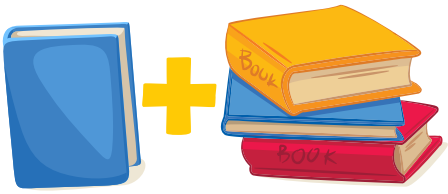

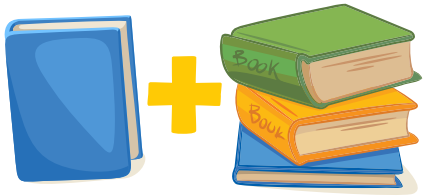

Circle the correct answer. 1 + 3 = __

2 3 4

Copyright © 2019 Kids Academy Company. All rights reserved

Get more worksheets at www.kidsacademy.mobi