Making 17 with the Weather

Trace a line to the missing number to make 17.

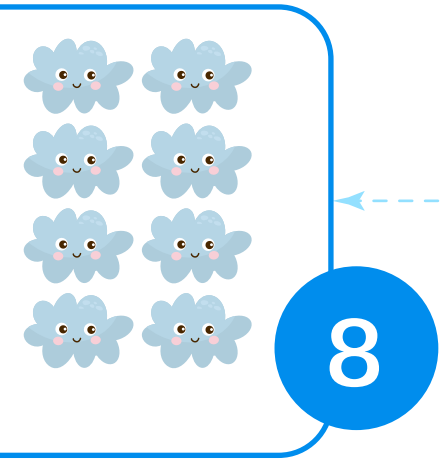

8

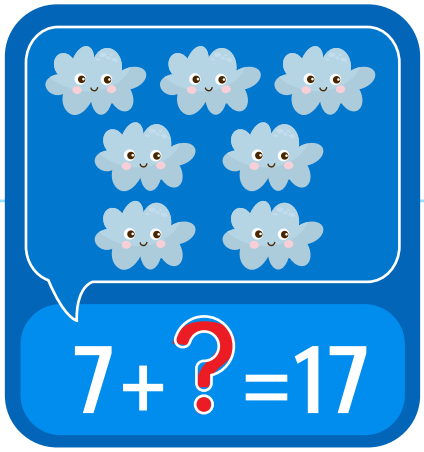

7 + ? = 17

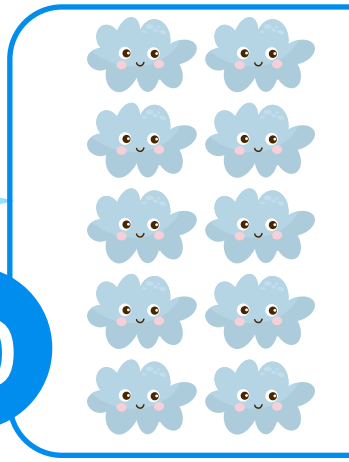

10

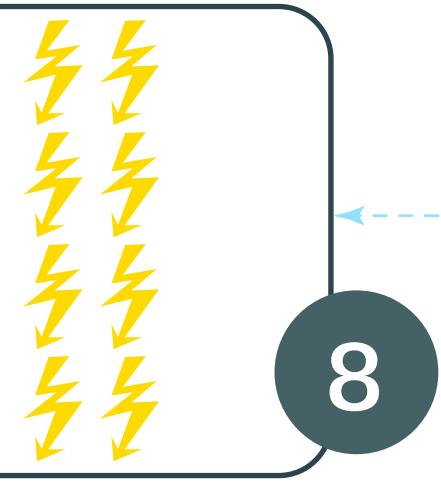

8

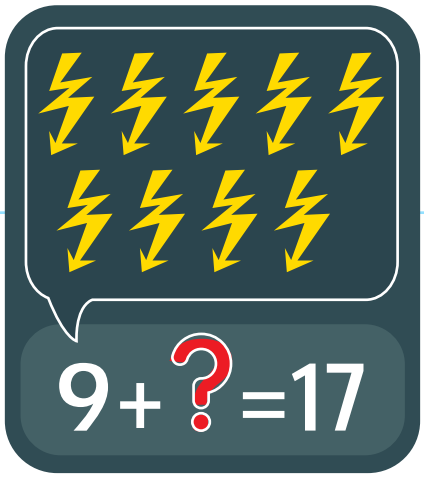

9 + ? = 17

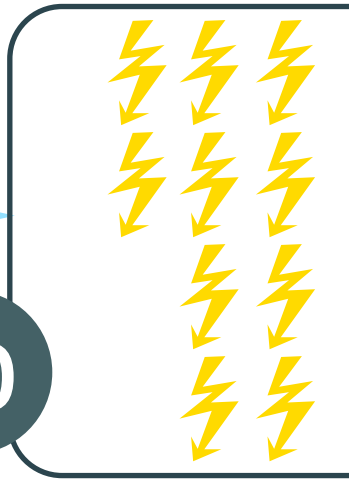

10

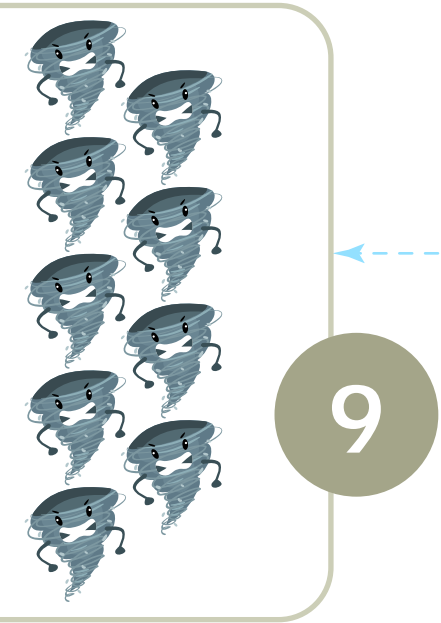

9

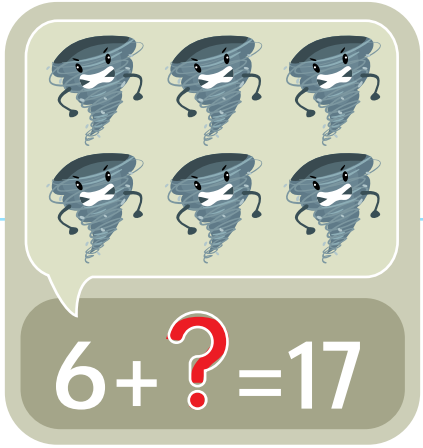

6 + ? = 17

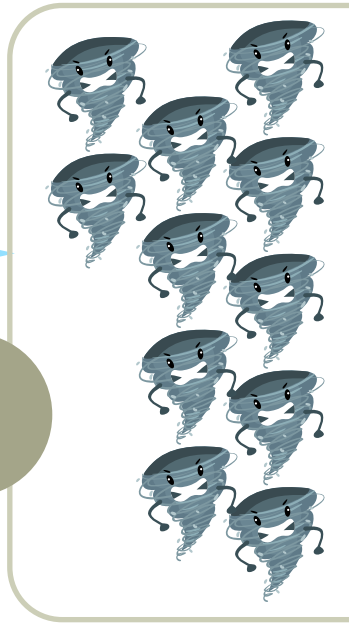

11

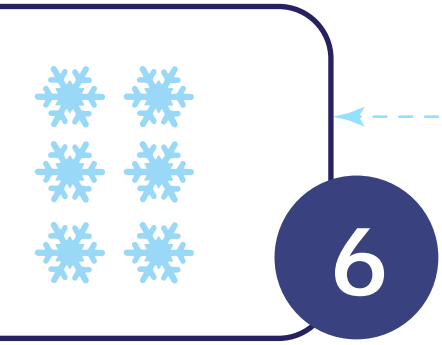

6

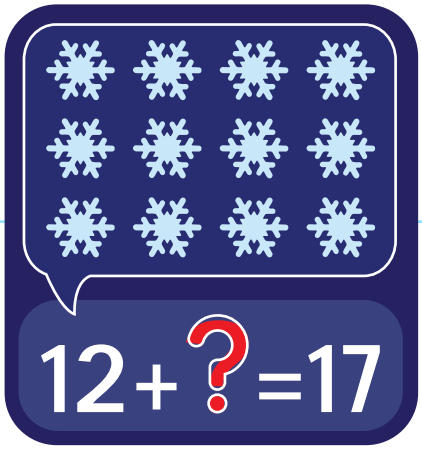

12 + ? = 17

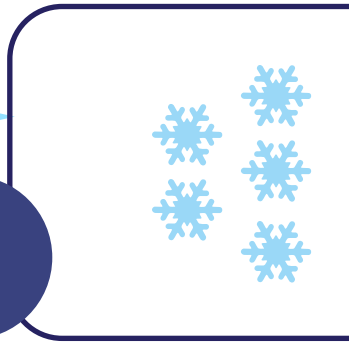

5

Copyright © 2019 Kids Academy Company. All rights reserved

Get more worksheets at www.kidsacademy.mobi